# Long vs Short

Name _____

Score _____

BMS:I:15

Number the objects from longest to shortest.

1)

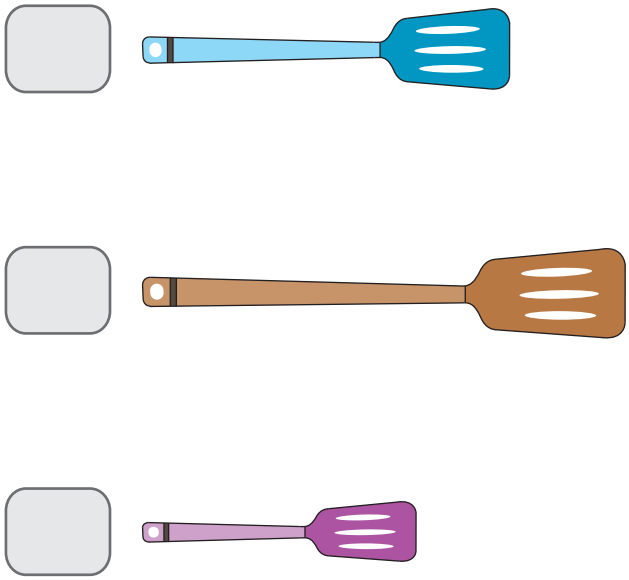

2)

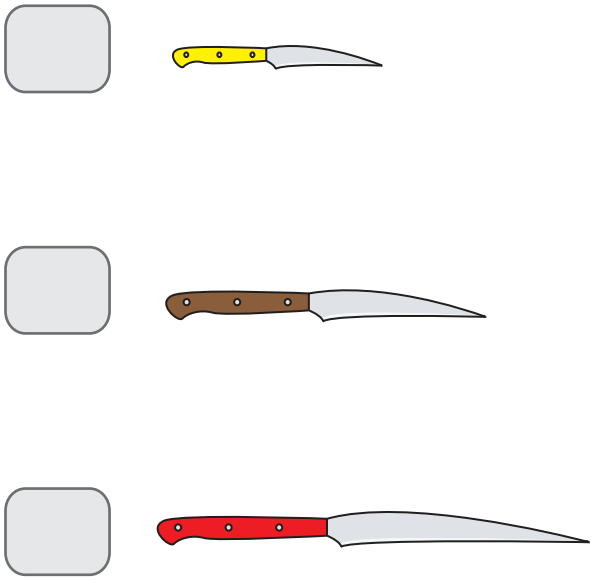

3)

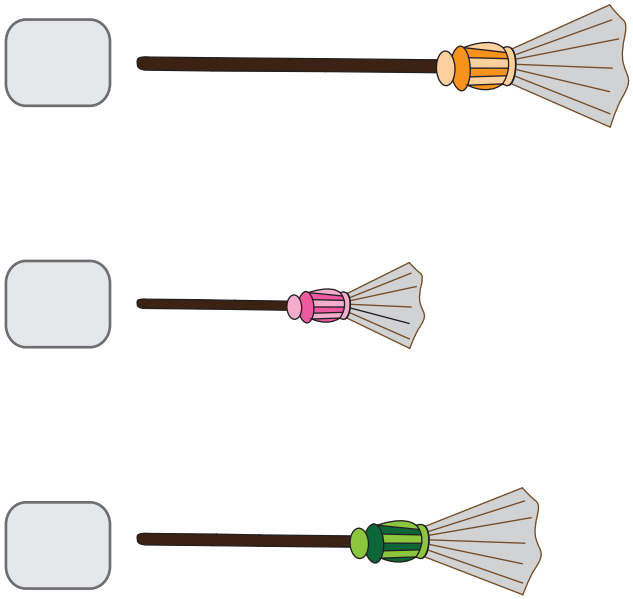

4)

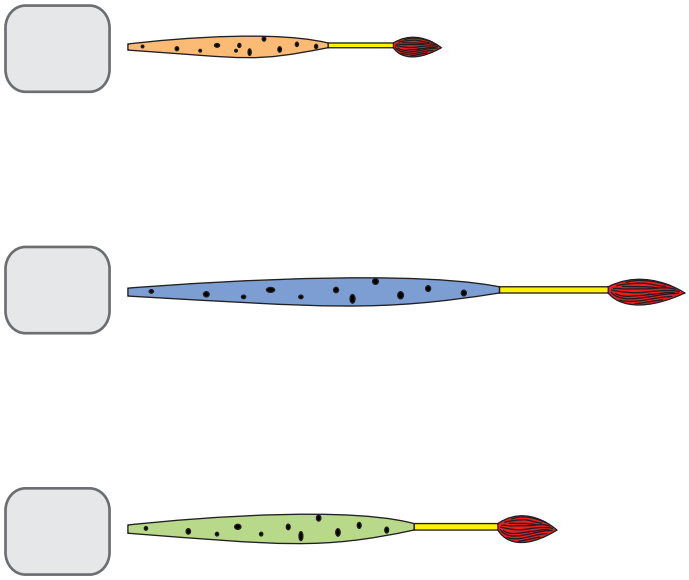

# Long vs Short

Answer key

Name _____

Score _____

BMS:I:15

Number the objects from longest to shortest.

1)

2 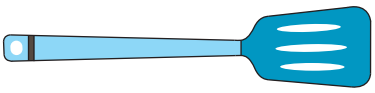

1 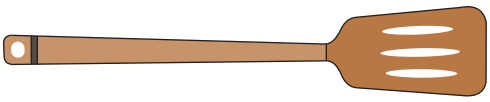

3 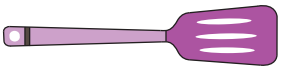

2)

3 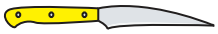

2 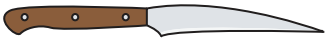

1 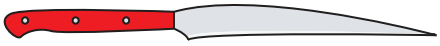

3)

1 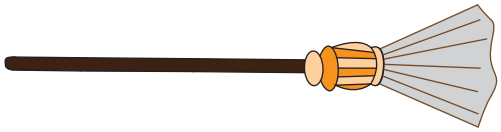

3 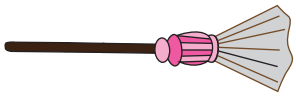

2 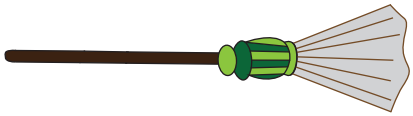

4)

3 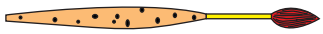

1 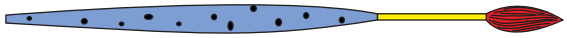

2 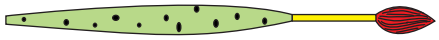