Big vs Small

Name _____

Score _____

BMS:I:05

Check mark the biggest object and cross out the smallest one.

1)

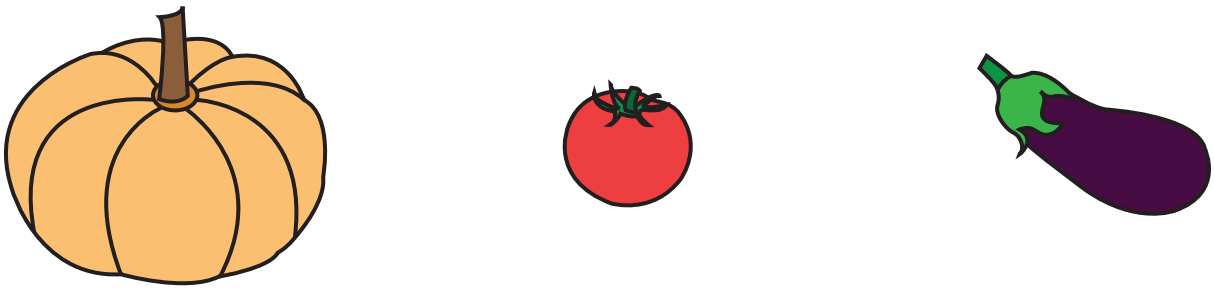

2)

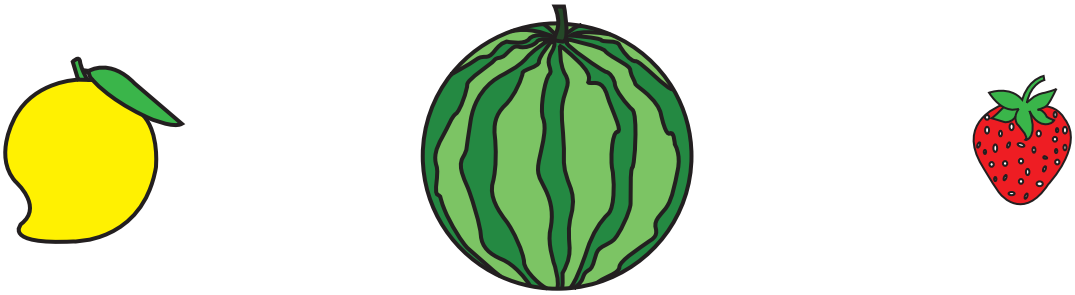

3)

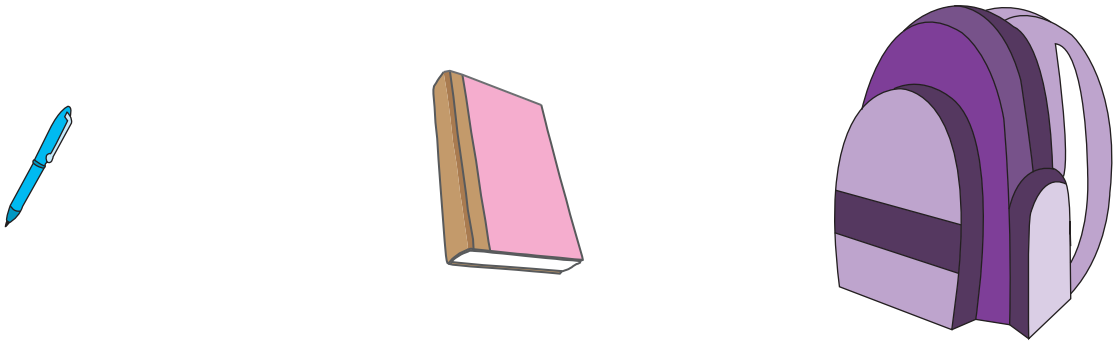

4)

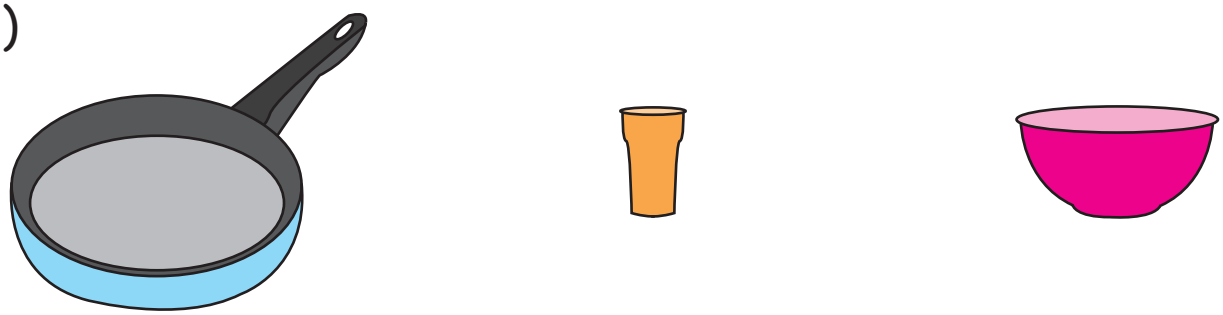

Big vs Small

Name _____

Score _____

Answer key

BMS:I:05

Check mark the biggest object and cross out the smallest one.

1)

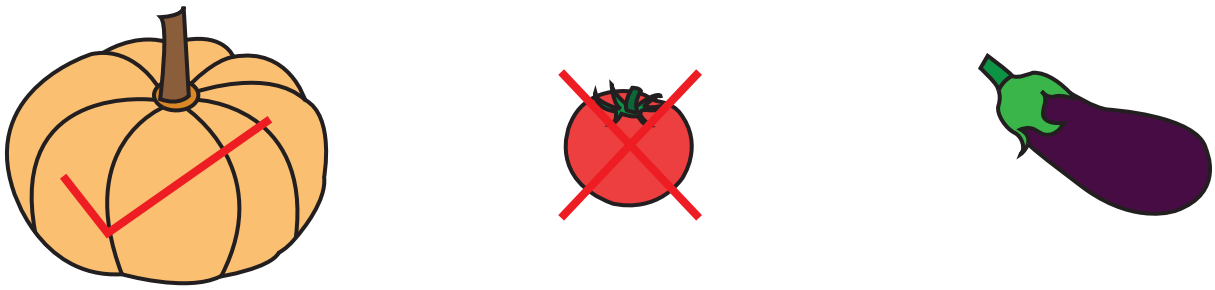

2)

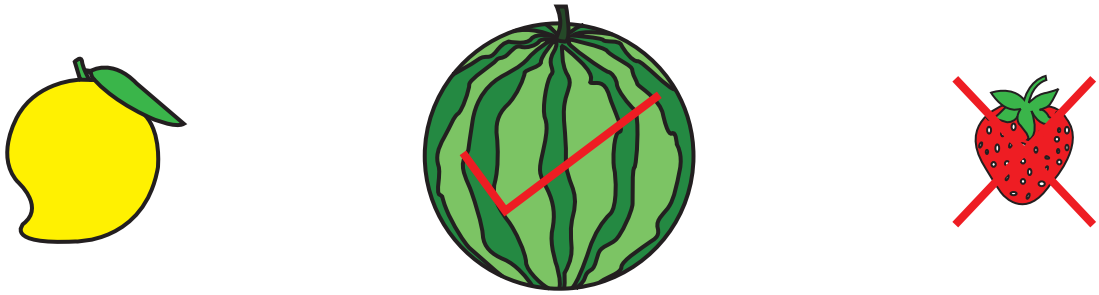

3)

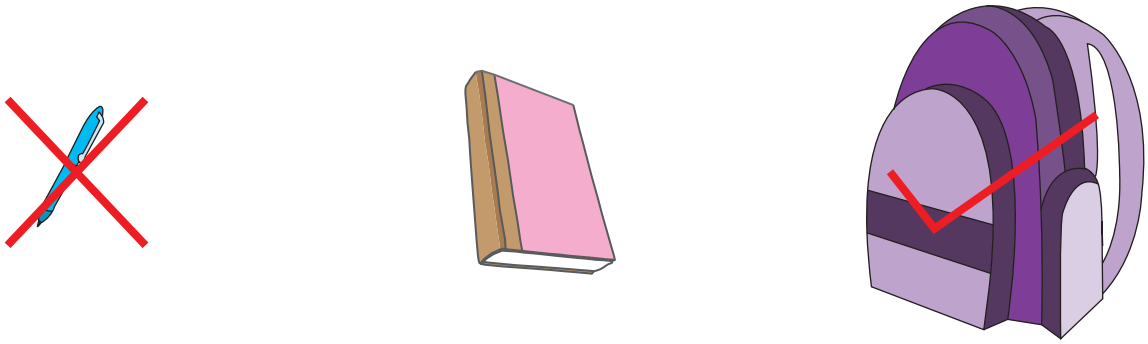

4)

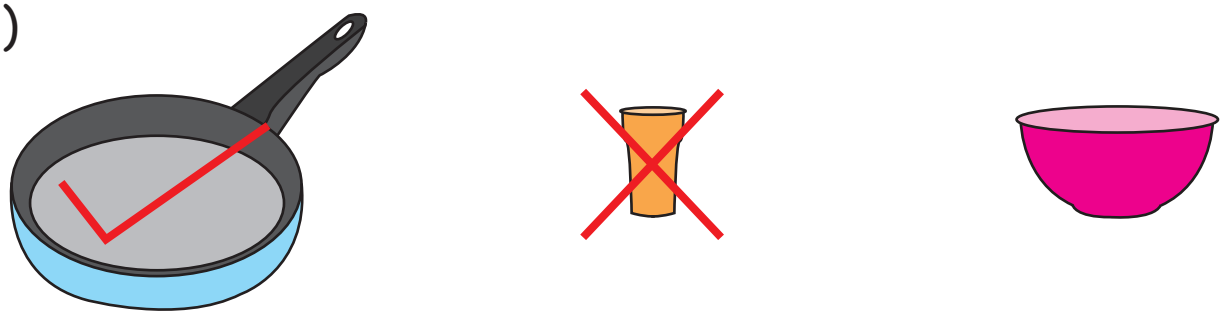