Big vs Small

Name _____

Score _____

BMS:I:02

A) Which is bigger? Circle it.

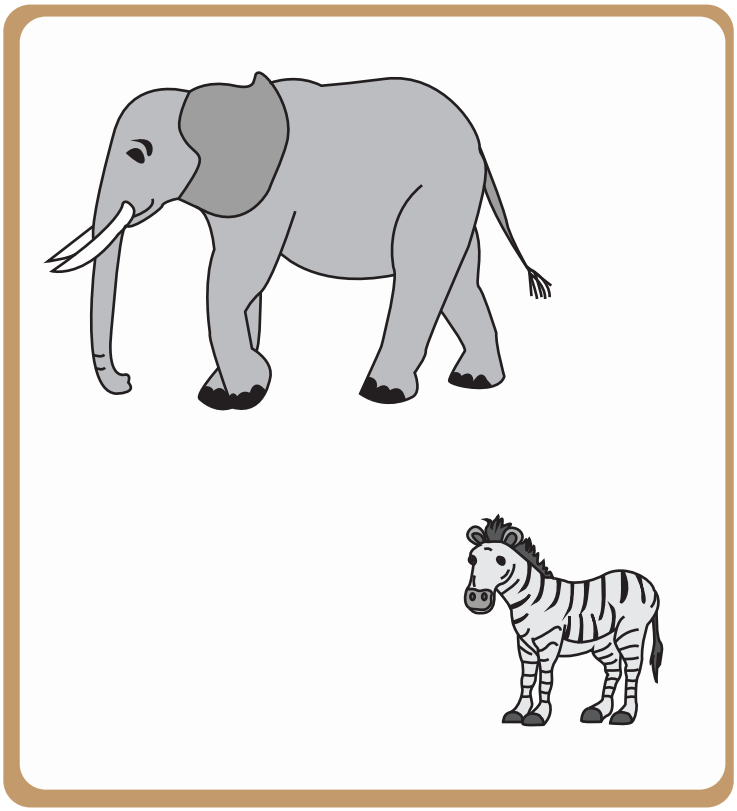

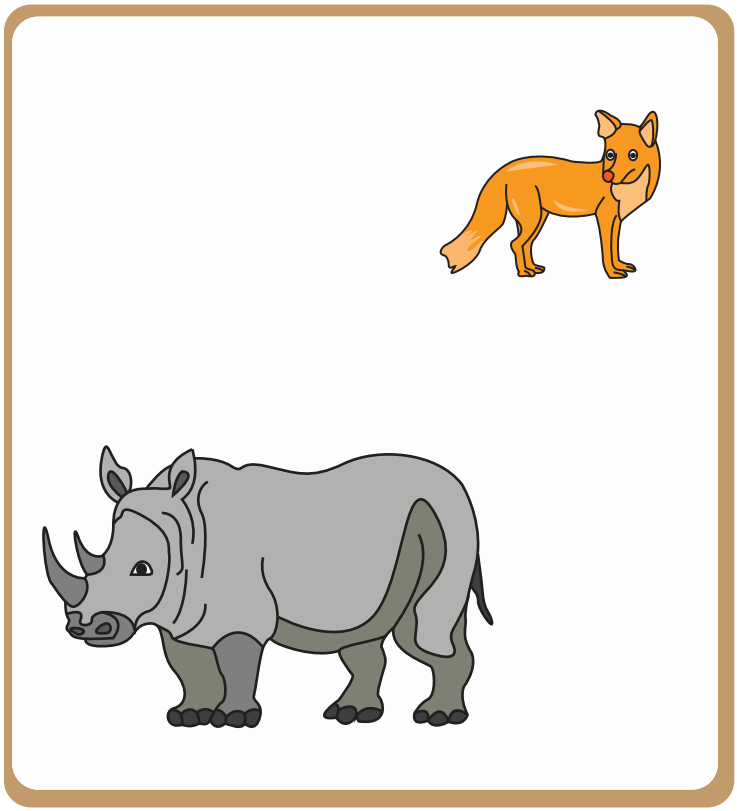

B) Which is smaller? Circle it.

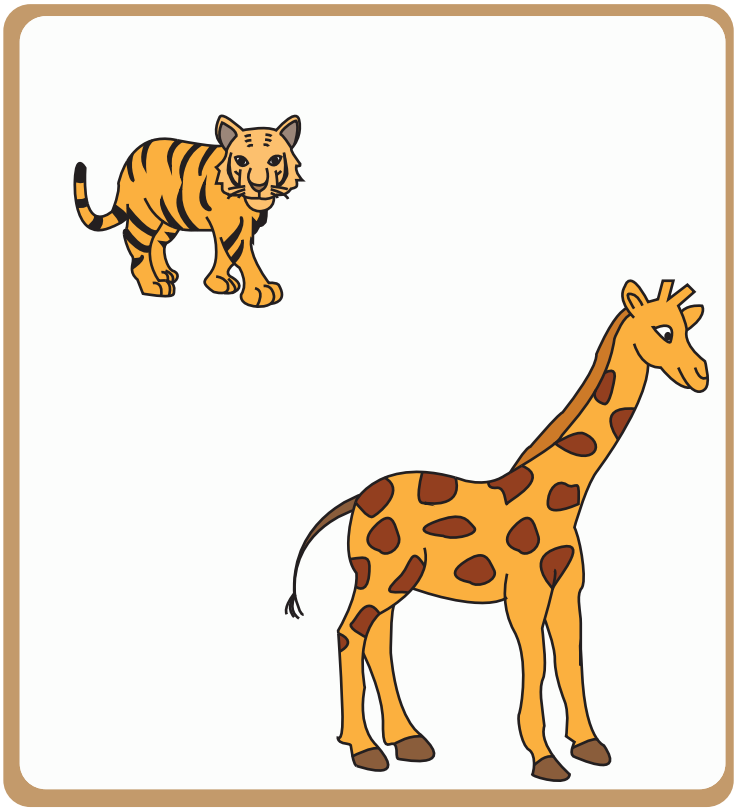

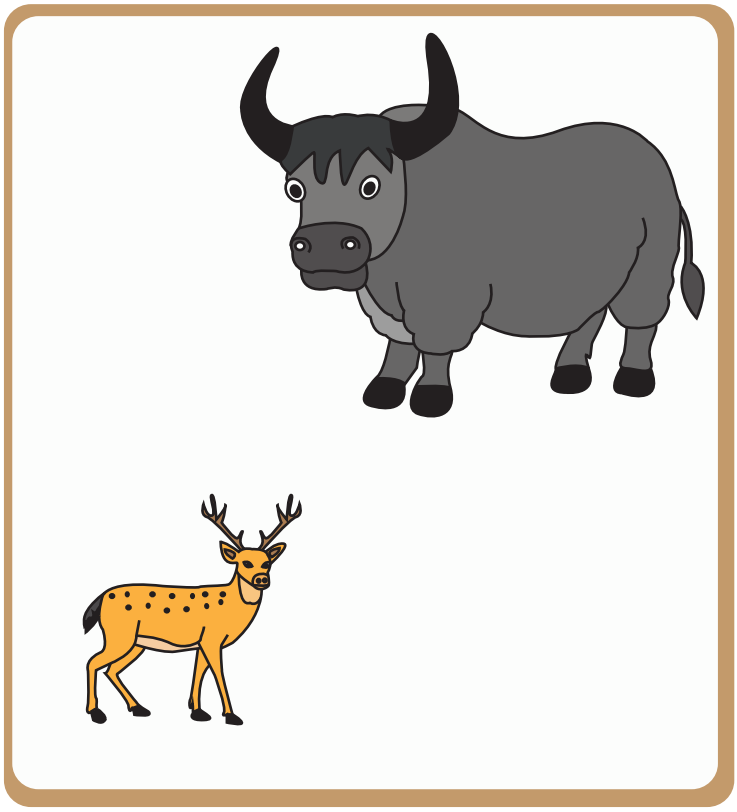

Big vs Small

Answer key

Name _____

Score _____

BMS:I:02

A) Which is bigger? Circle it.

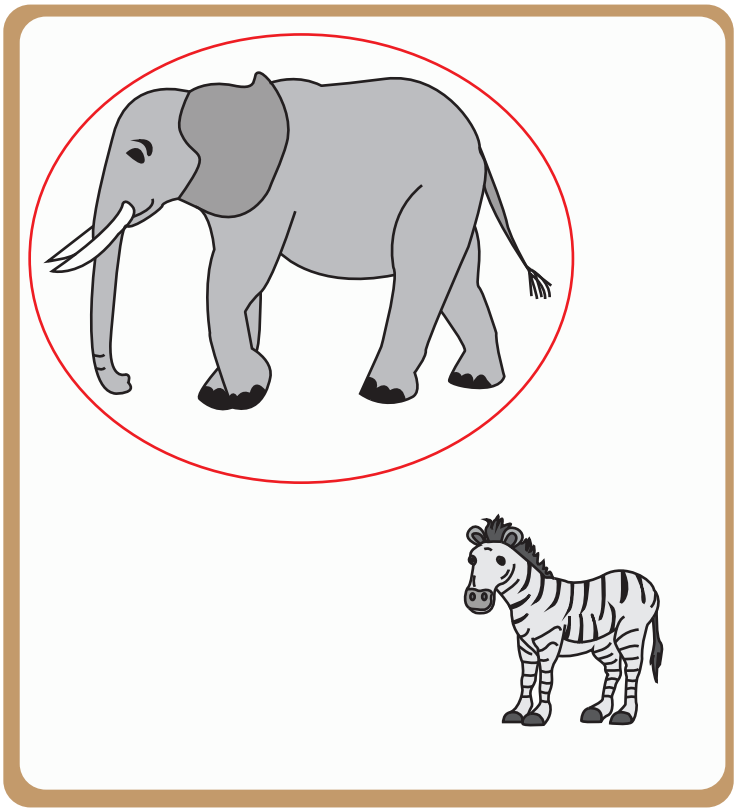

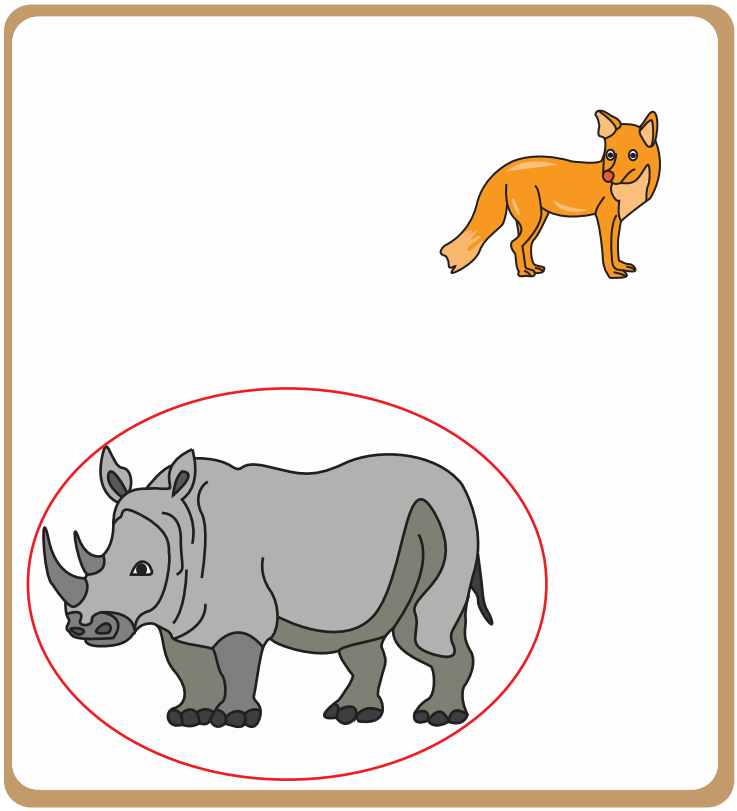

B) Which is smaller? Circle it.

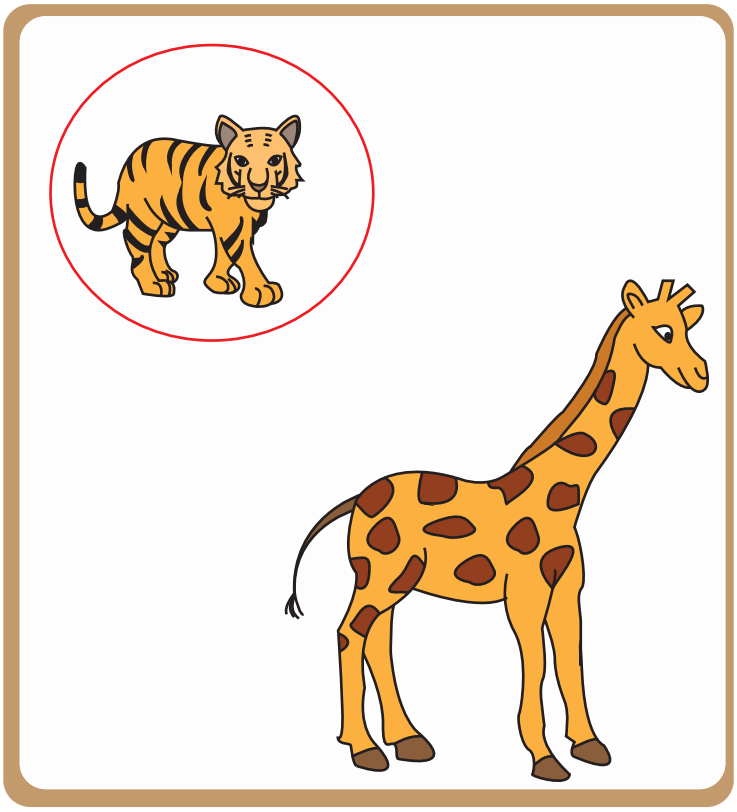

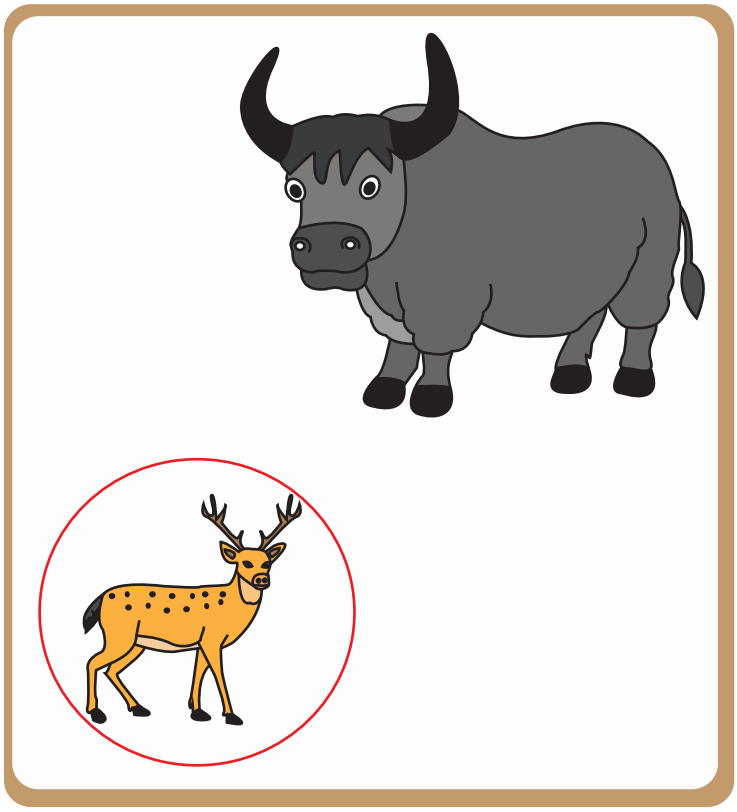