Draw and Interpret Bar Graph

Name _____

Score _____

BG:20

Joan made a tally chart of real-life shapes that he saw in the exhibition. Color the bar graph and answer the questions.

Square	Circle	Triangle	Kite	Rectangle
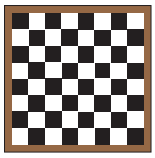	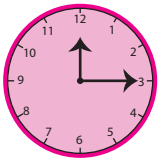	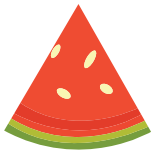	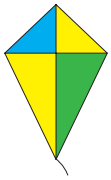	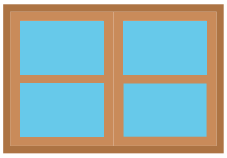
𝍸	𝍸 ||	|||	𝍸 𝍸	𝍸 ||||

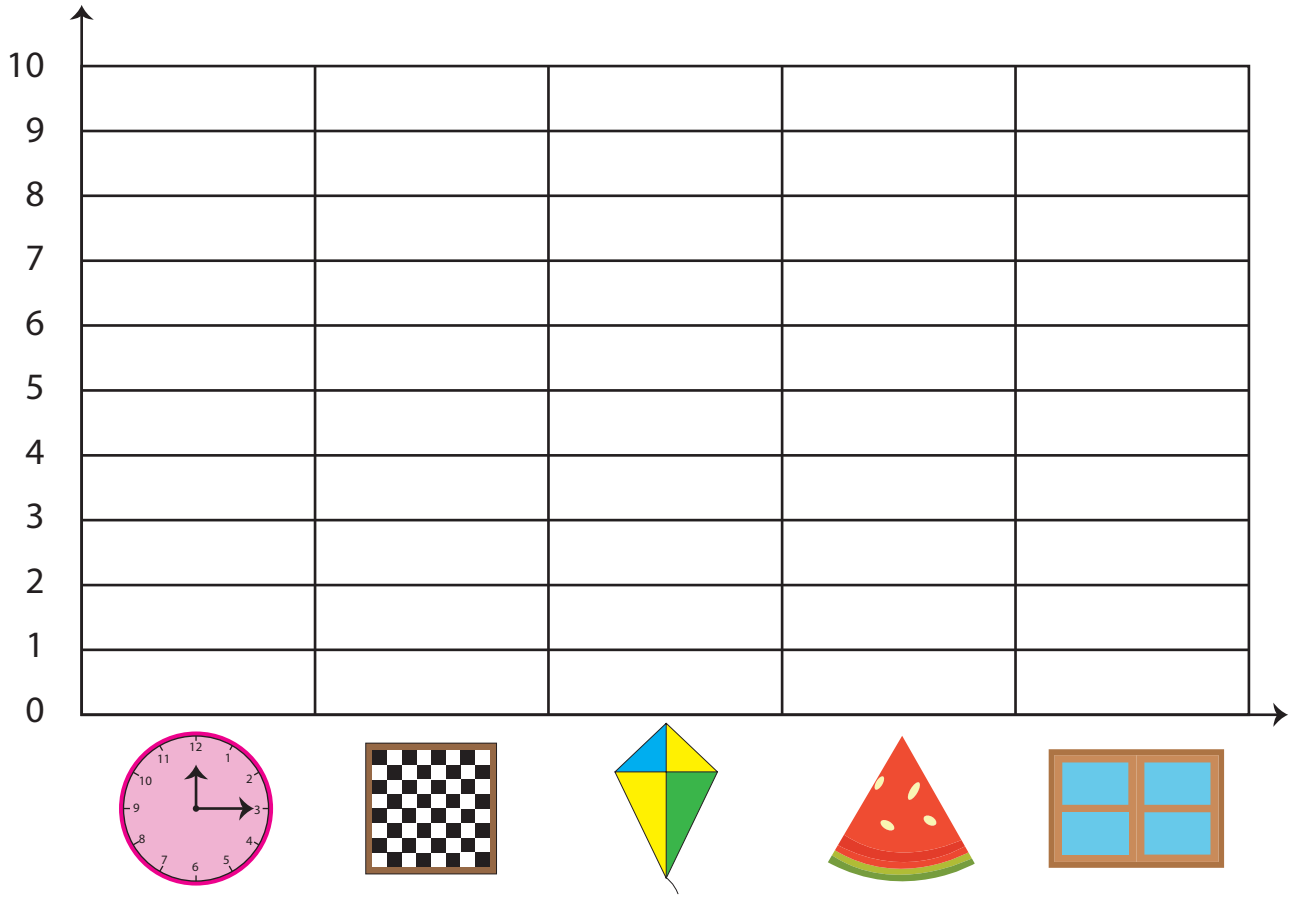

1) Which object did Joan see the most? _____

2) How many clocks did he see in the exhibition? _____

3) How many more chess boards did John see than watermelon? _____

4) How many objects are there in the exhibition? _____

Draw and Interpret Bar Graph

Name _____

Score _____

Answer key

BG:20

Joan made a tally chart of real-life shapes that he saw in the exhibition. Color the bar graph and answer the questions.

Square	Circle	Triangle	Kite	Rectangle
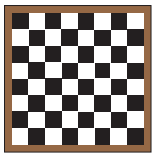	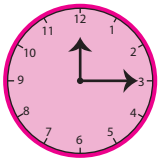	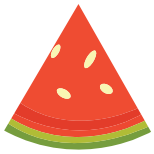	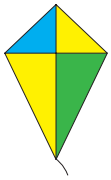	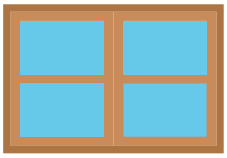
𝍸	𝍸 𝍸 ||	|||	𝍸 𝍸	𝍸 ||||

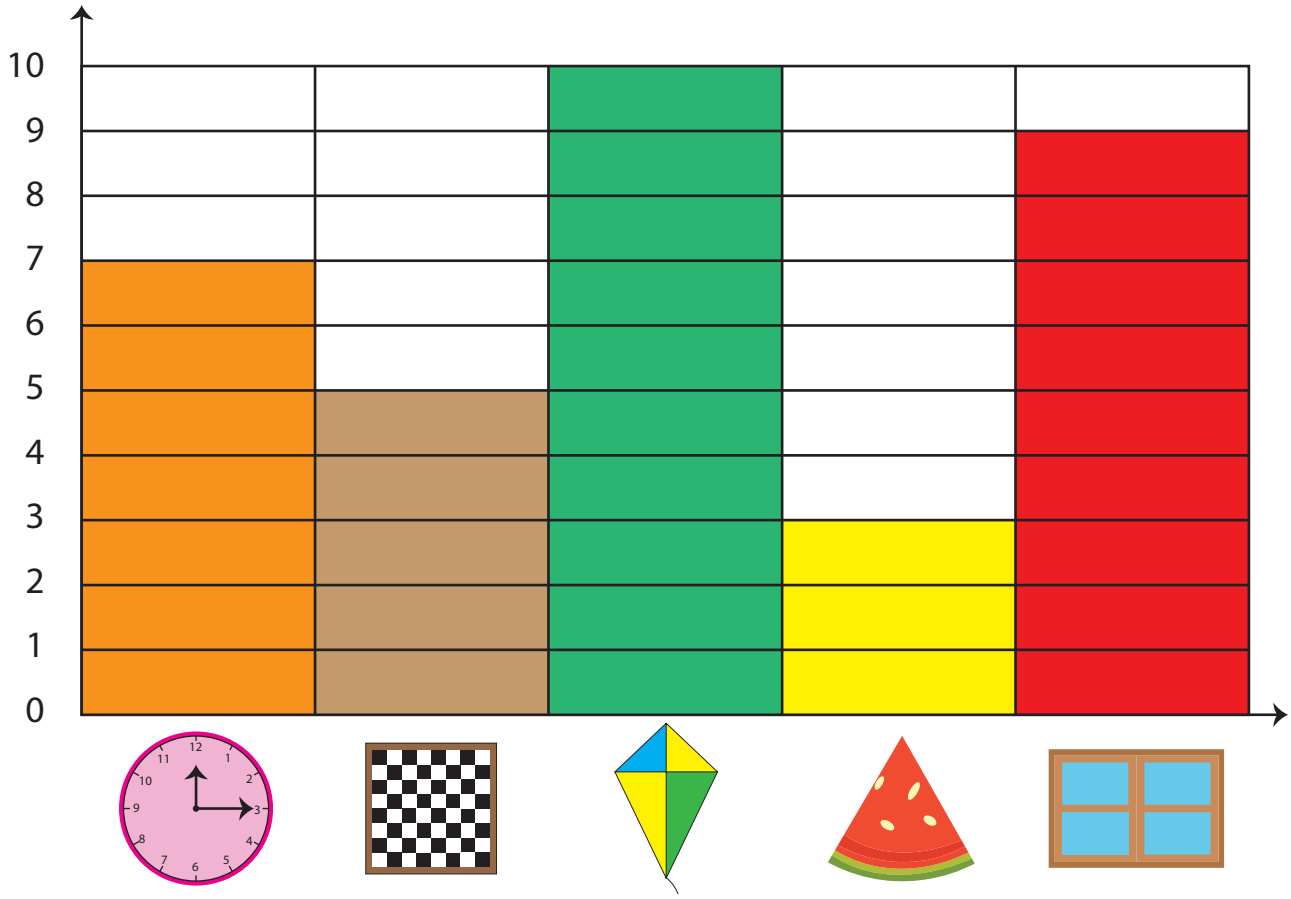

1) Which object did Joan see the most? **kite**

2) How many clocks did he see in the exhibition? **7 clocks**

3) How many more chess boards did John see than watermelon? **2 chess board**

4) How many objects are there in the exhibition? **34 objects**