Drawing Bar Graph

Name _____

Score _____

BG:06

Make a bar graph to show the number of insects of each type by coloring the boxes.

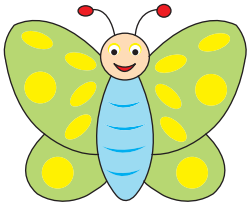	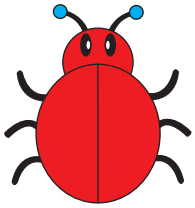	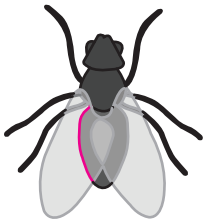	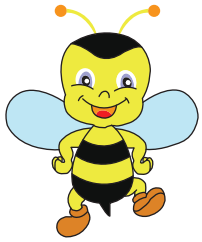
8	**20**	**12**	**16**

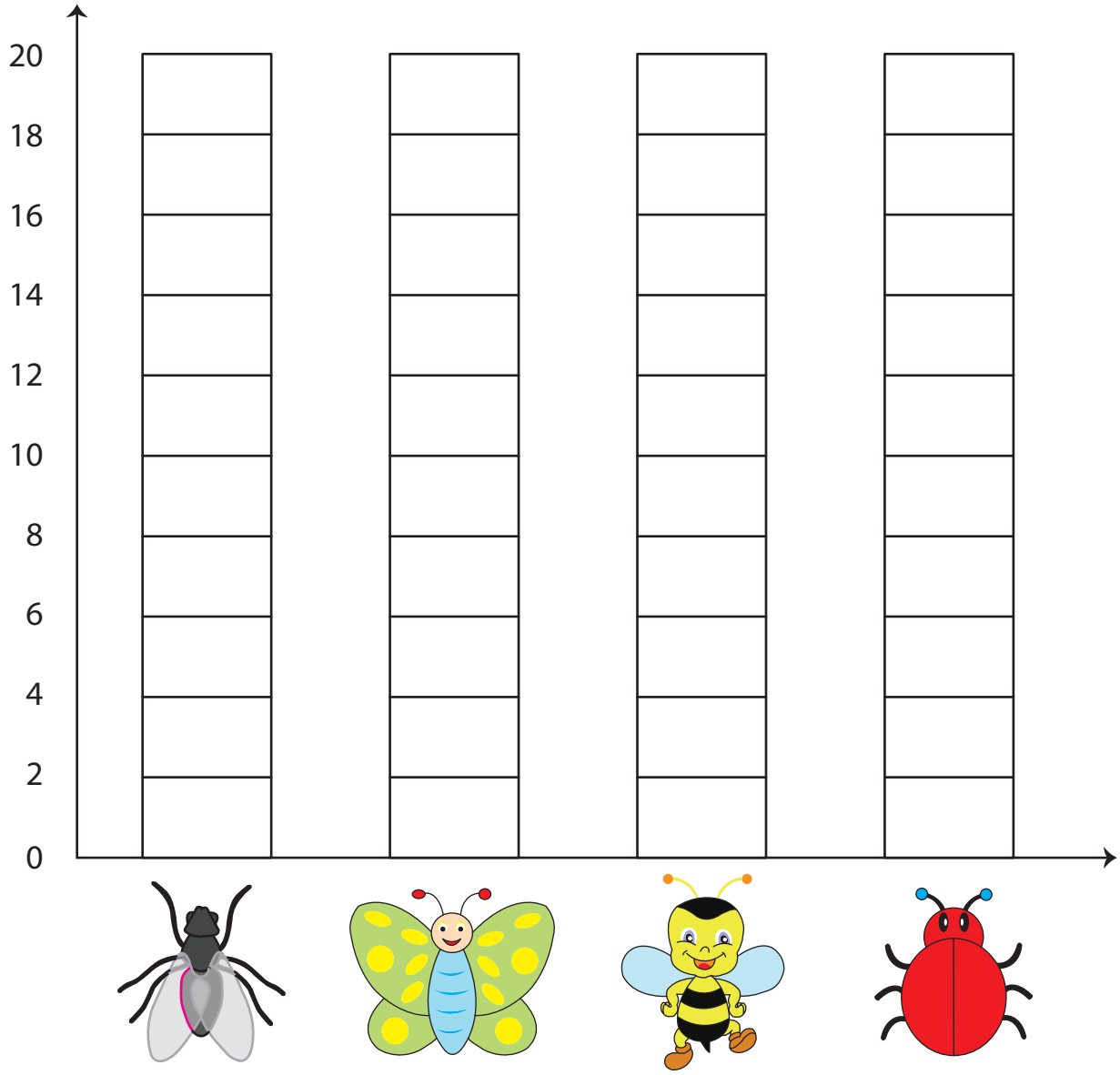

Drawing Bar Graph

Name _____

Score _____

Answer key

BG:06

Make a bar graph to show the number of insects of each type by coloring the boxes.

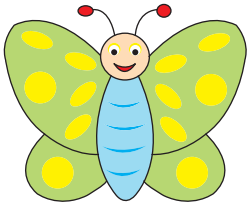	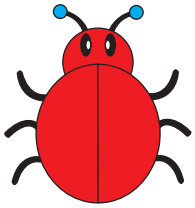	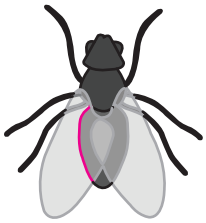	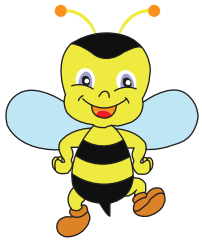
8	**20**	**12**	**16**

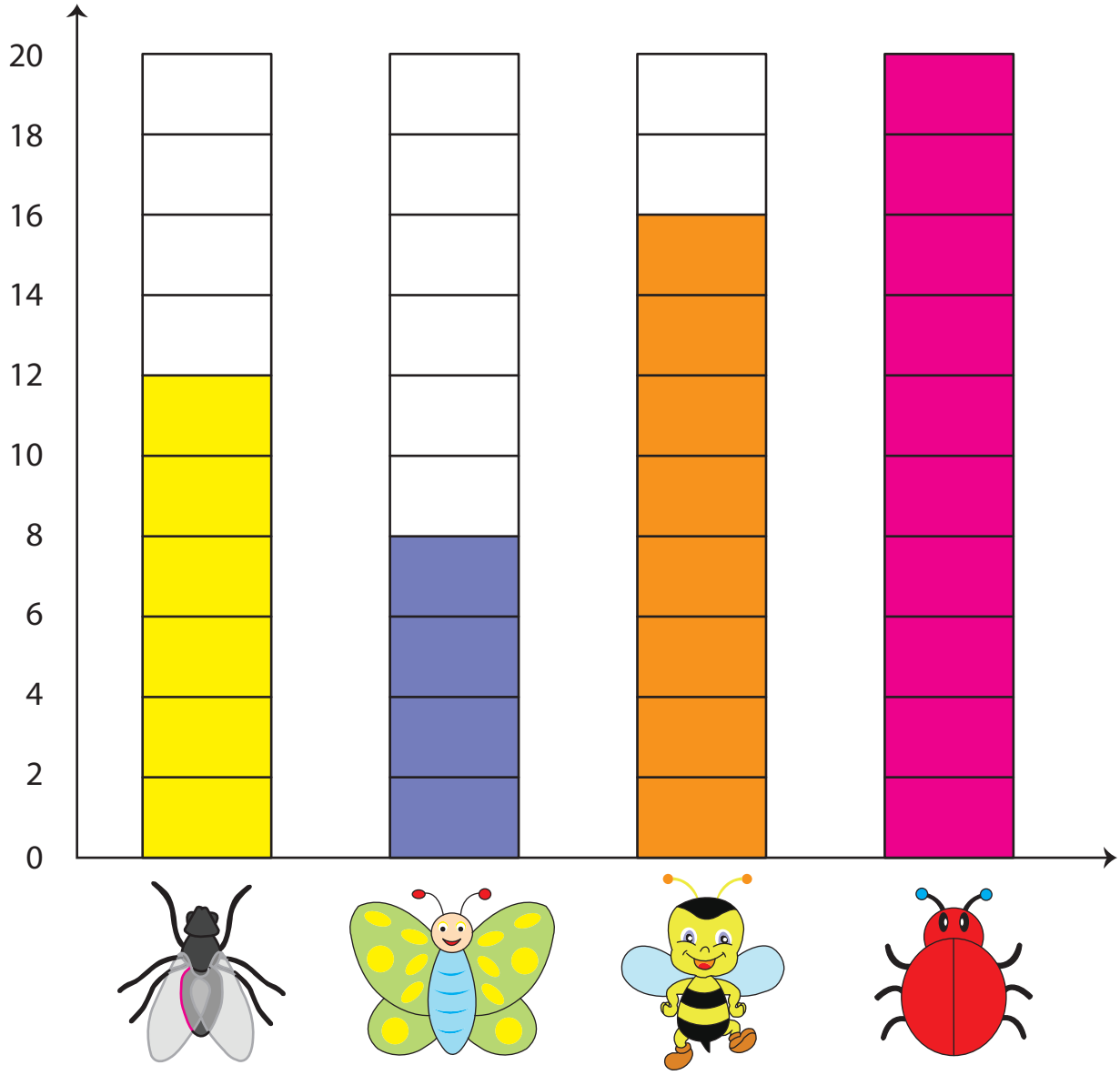