TALLY MARKS

Answer key

Name _____

Score _____

TS24

Count and draw the tally marks. Also circle the equivalent number from the choices shown below.

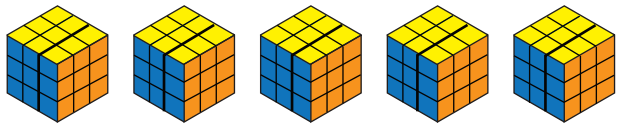

1 2 3 4 5

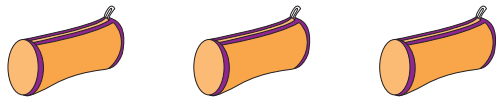

1 2 3 4 5

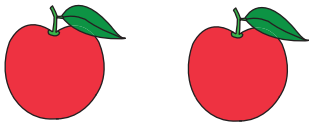

1 2 3 4 5

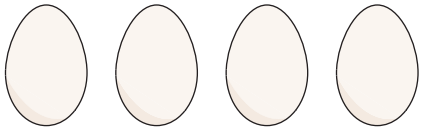

1 2 3 4 5

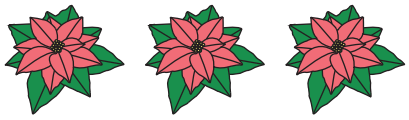

1 2 3 4 5

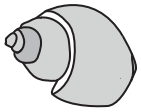

1 2 3 4 5

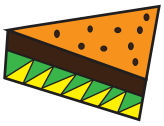

1 2 3 4 5

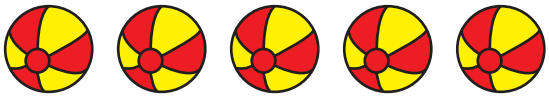

1 2 3 4 5

TALLY MARKS

Answer key

Name _____

Score _____

TS24

Count and draw the tally marks. Also circle the equivalent number from the choices shown below.

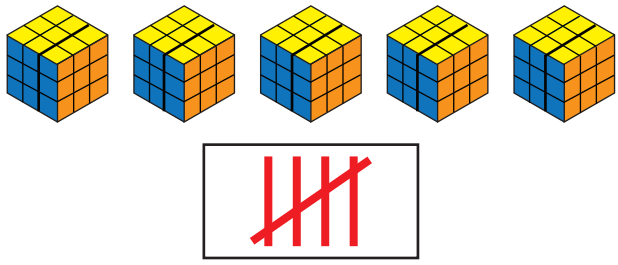

1 2 3 4 5

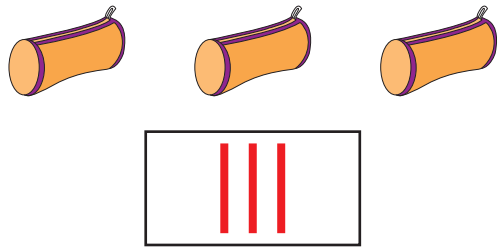

1 2 3 4 5

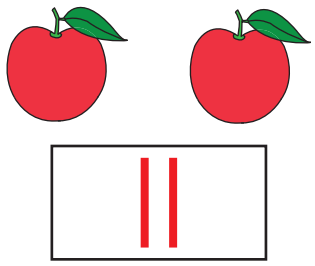

1 2 3 4 5

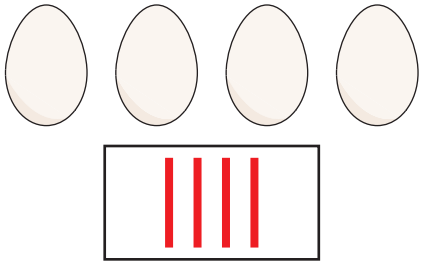

1 2 3 4 5

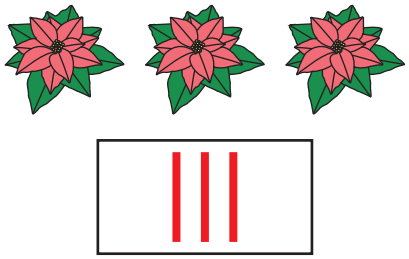

1 2 3 4 5

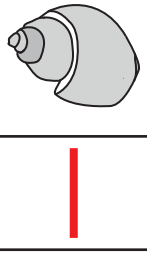

1 2 3 4 5

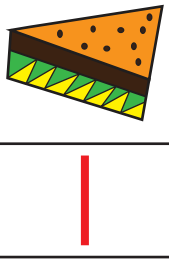

1 2 3 4 5

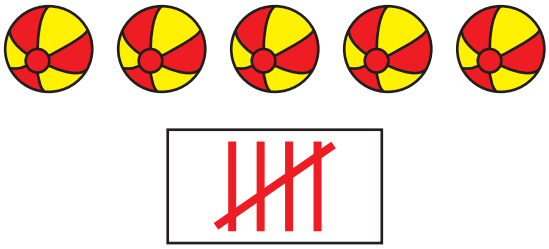

1 2 3 4 5