Circle the Difference

Name _____

Score _____

SS:V:05

Circle the two numbers that gives the difference shown on each cap.

1)

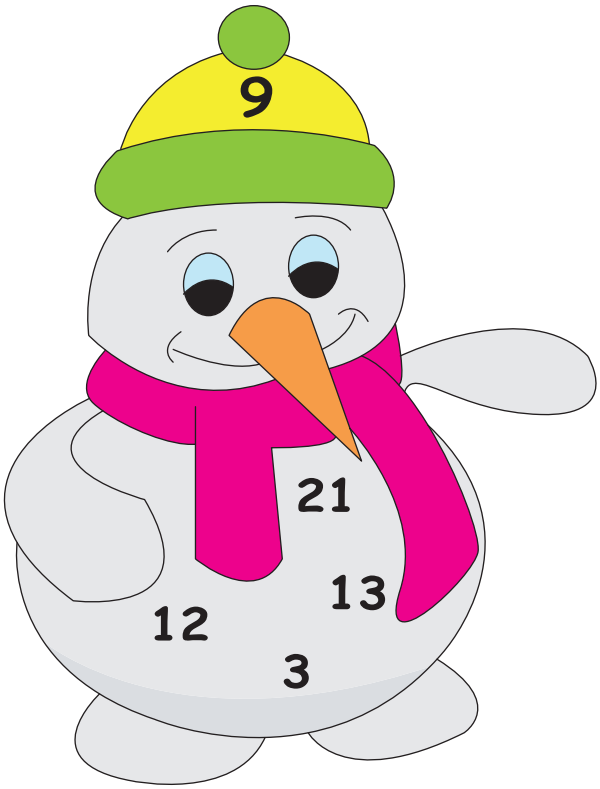

2)

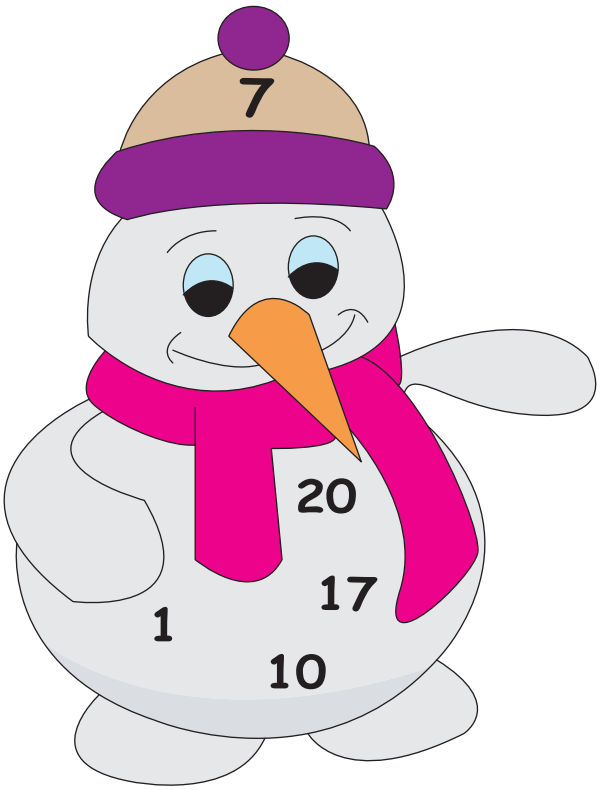

3)

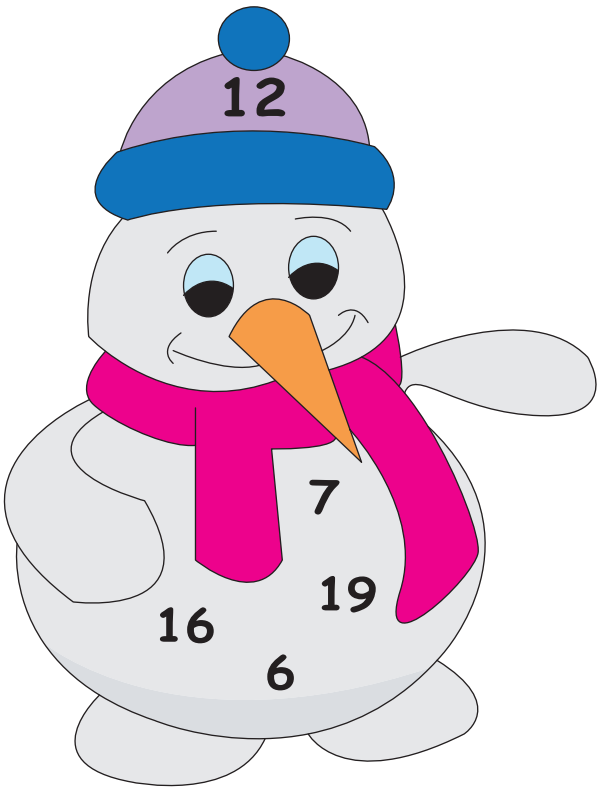

4)

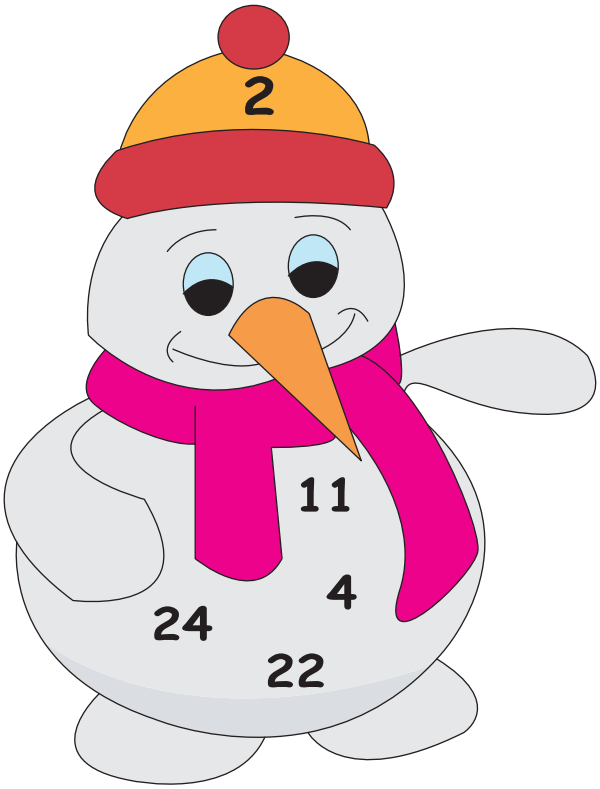

Circle the Difference

Answer key

Name _____

Score _____

SS:V:05

Circle the two numbers that gives the difference shown on each cap.

1)

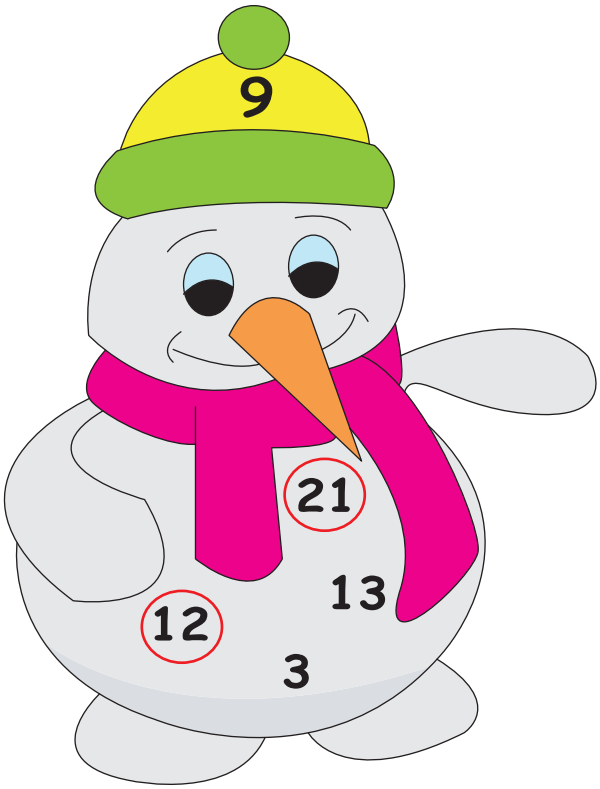

2)

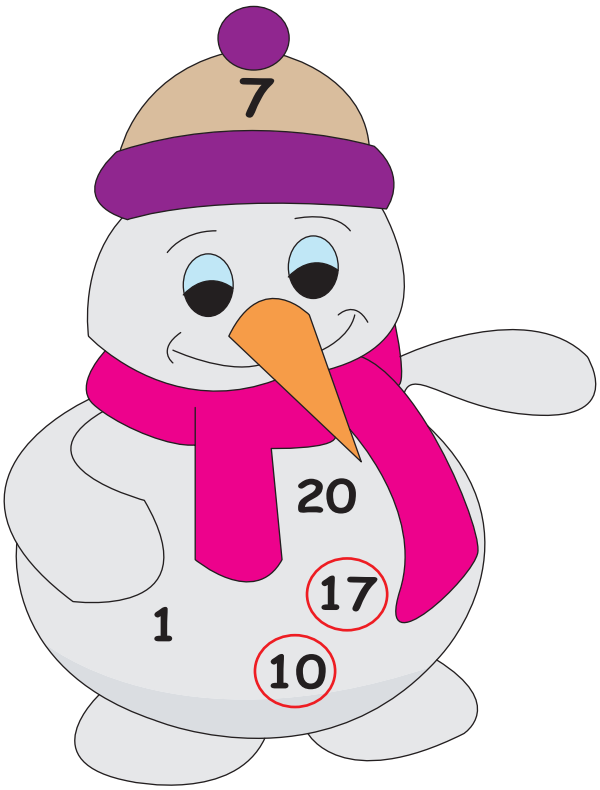

3)

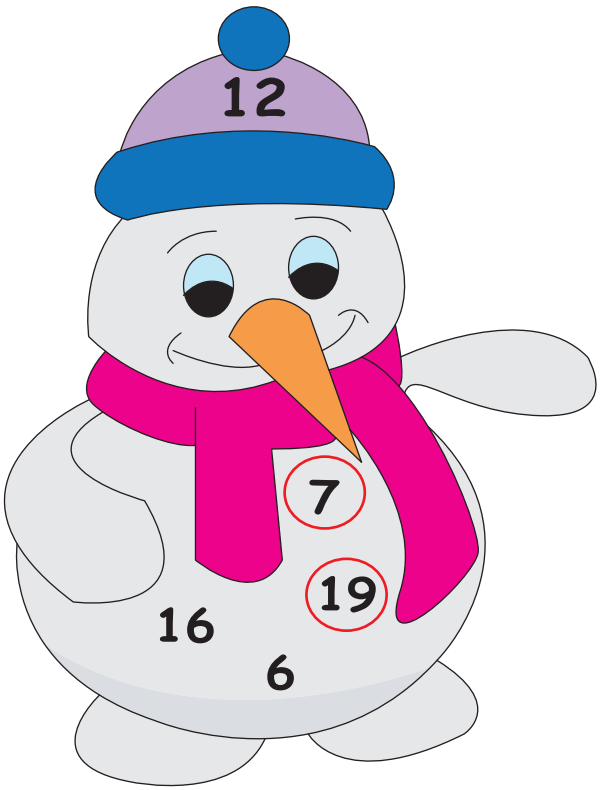

4)

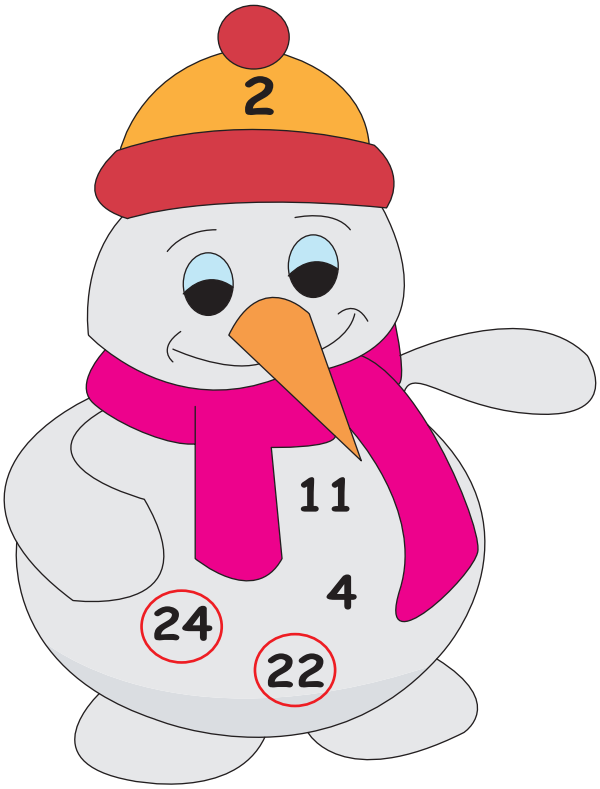