Subtraction using Shapes

Name _____

Score _____

SS:III:11

Count the shapes and find the difference.

1)

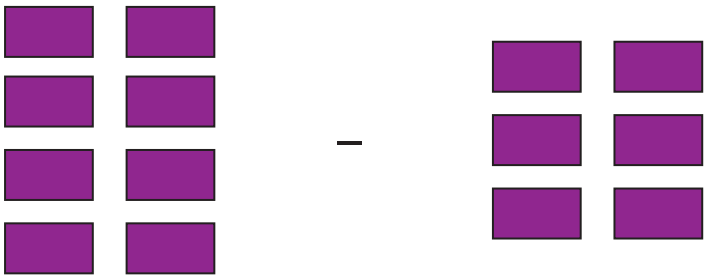

– = ☐

2)

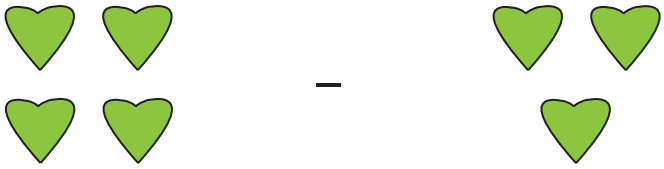

– = ☐

3)

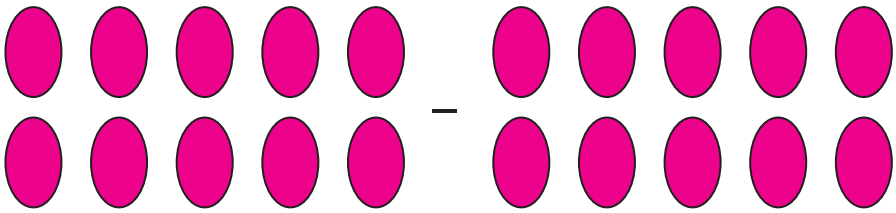

– = ☐

4)

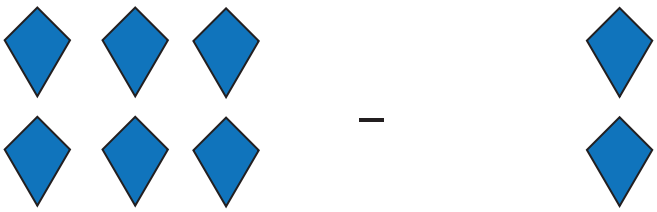

– = ☐

5)

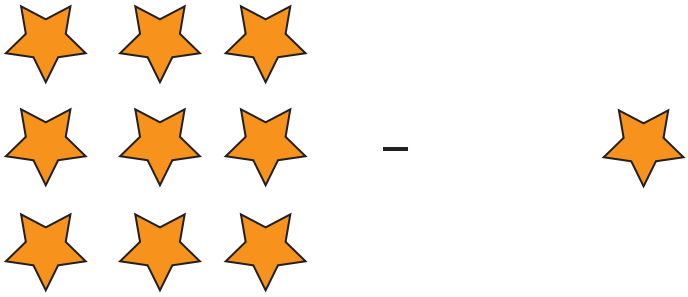

– = ☐

Name _____

Subtraction using Shapes

Score _____

Answer key

SS:III:11

Count the shapes and find the difference.

1) 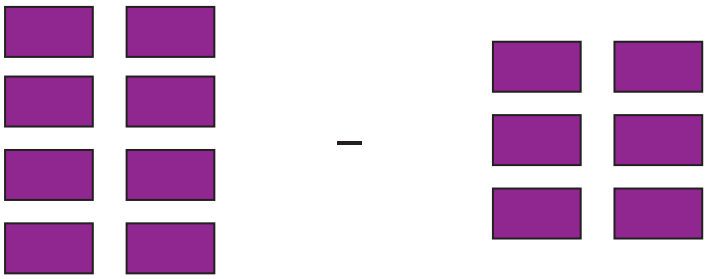 = **2**

2) 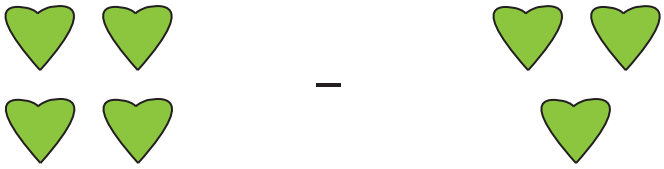 = **1**

3) 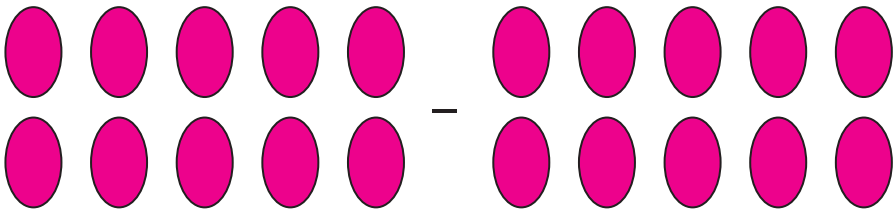 = **0**

4) 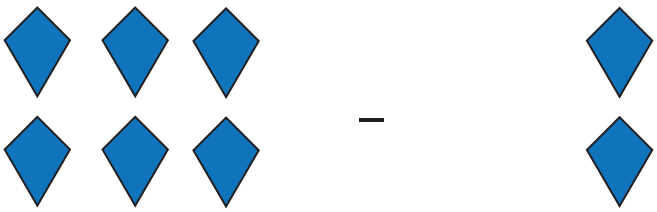 = **4**

5) 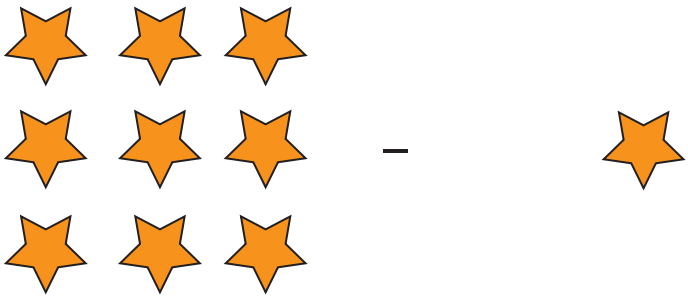 = **8**