Picture Subtraction

Name _____

Score _____

SS:III:03

Count and subtract.

1)

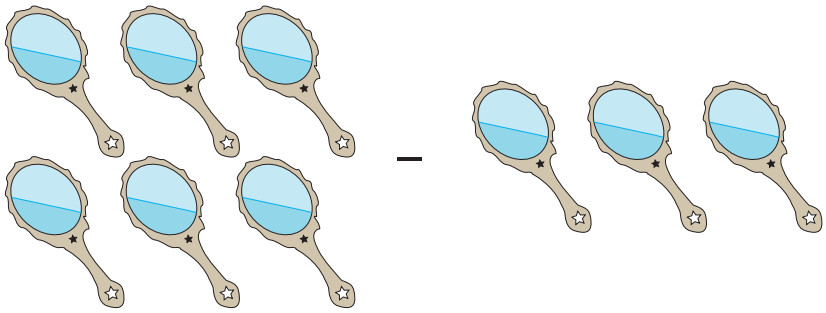

_ _ =

2)

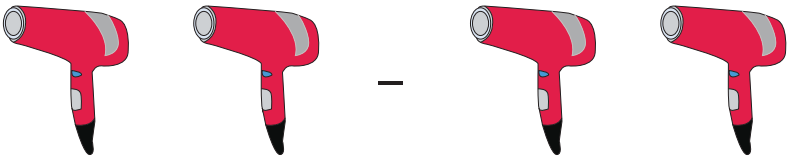

_ _ =

3)

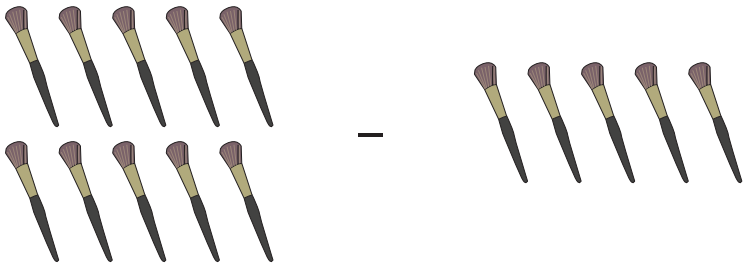

_ _ =

4)

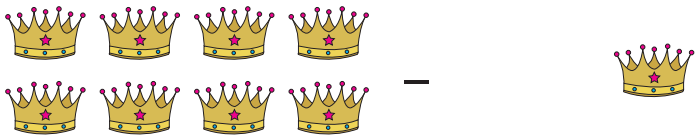

_ _ =

5)

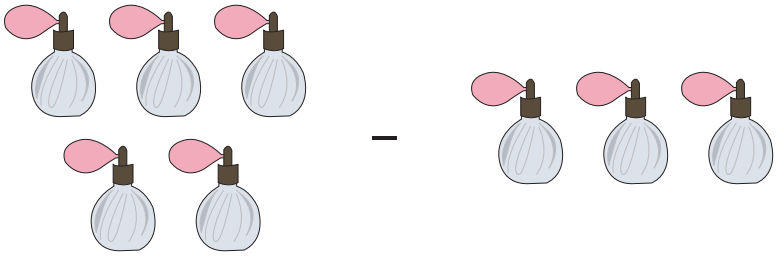

_ _ =

Name _____

Score _____

Picture Subtraction

Answer key

SS:III:03

Count and subtract.

1) 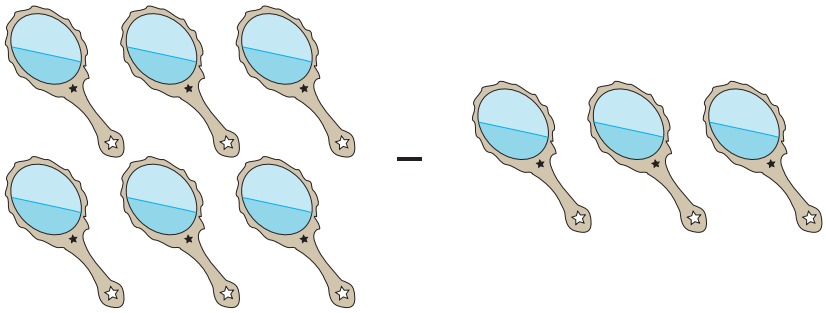

= **3**

2) 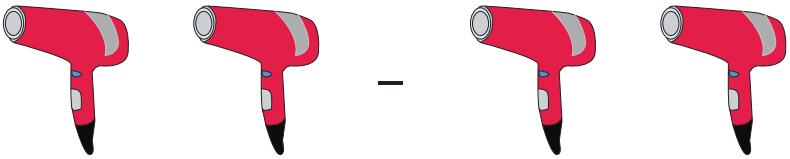

= **0**

3) 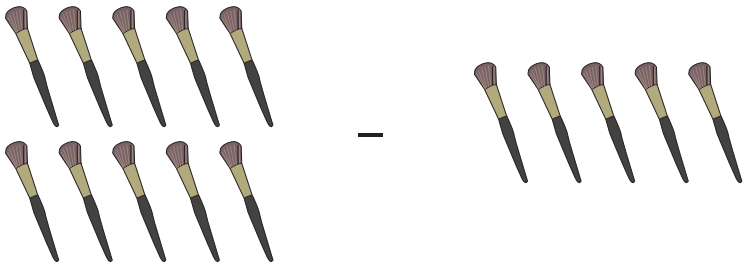

= **5**

4) 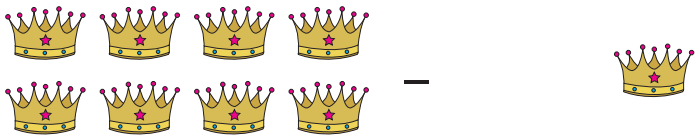

= **7**

5) 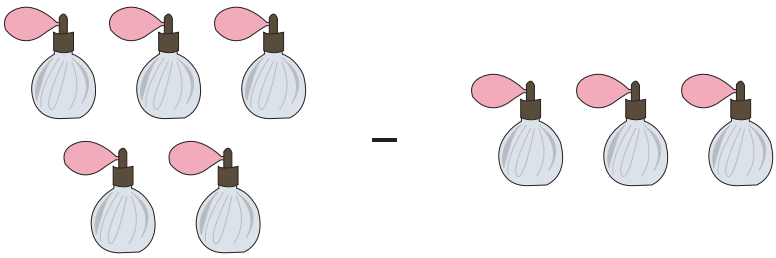

= **2**