# Picture Subtraction

Name _____

Score _____

SS:III:02

Count and subtract.

1)

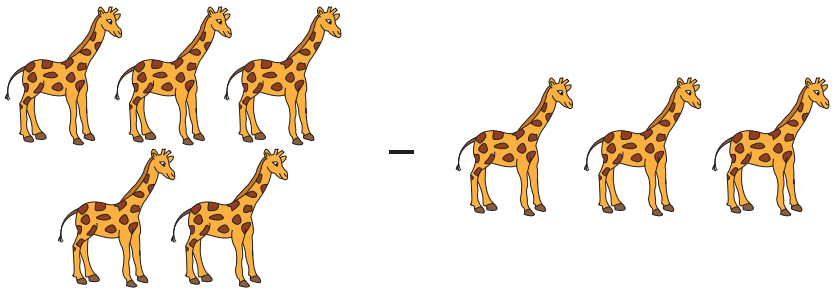

– = ☐

2)

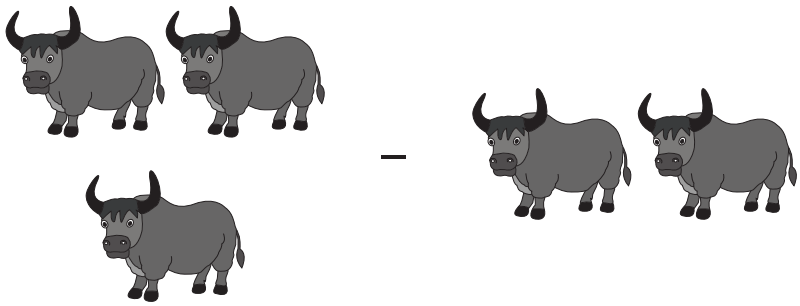

– = ☐

3)

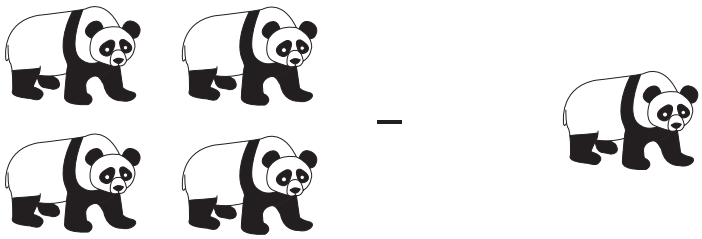

– = ☐

4)

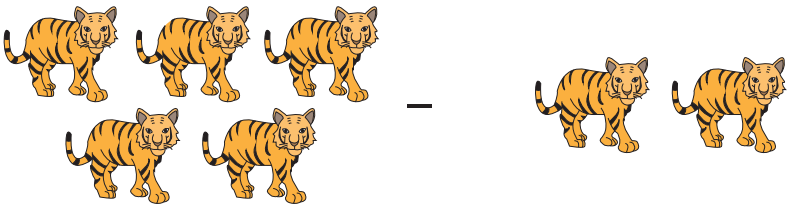

– = ☐

5)

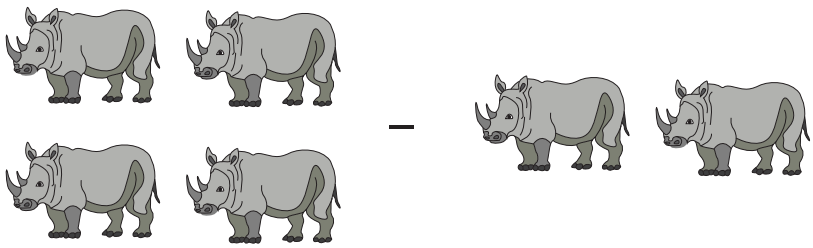

– = ☐

Name _____

# Picture Subtraction

Score _____

**Answer key**

SS:III:02

Count and subtract.

1) 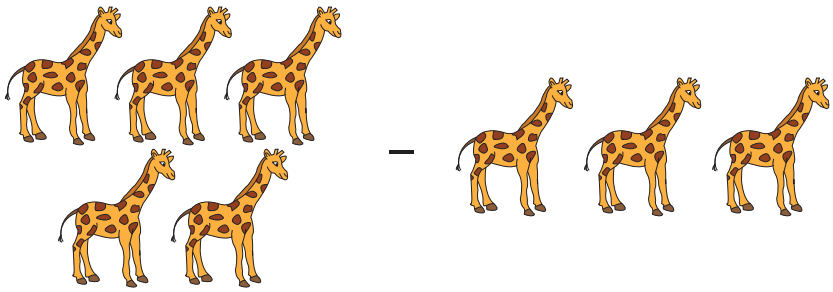 = **2**

2) 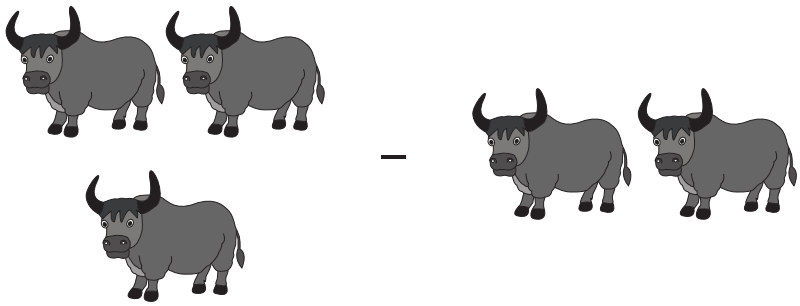 = **1**

3) 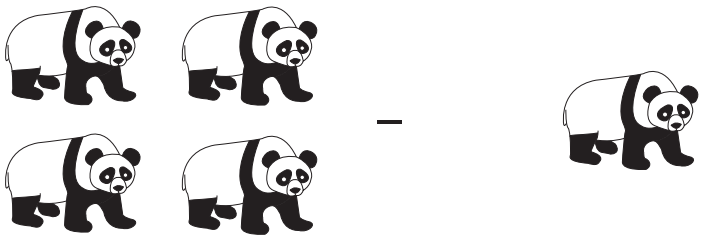 = **3**

4) 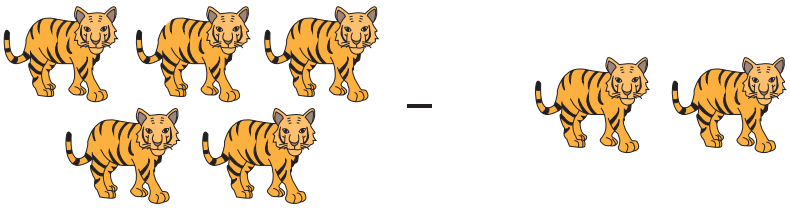 = **3**

5) 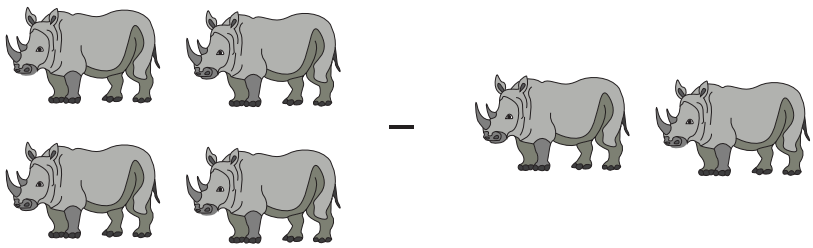 = **2**