Picture Subtraction

Name _____

Score _____

SS:III:01

Count and subtract.

1)

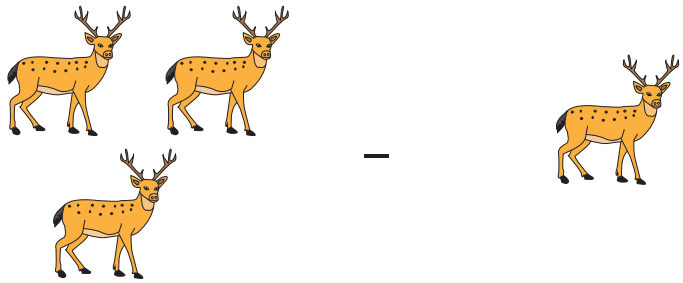

– =

2)

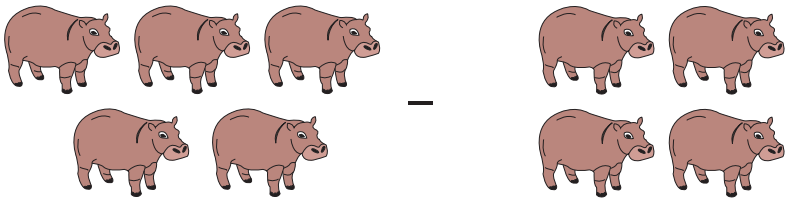

– =

3)

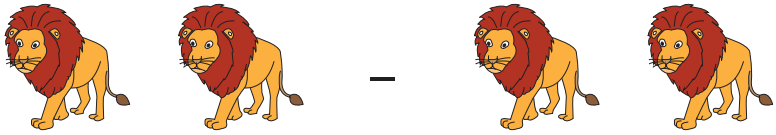

– =

4)

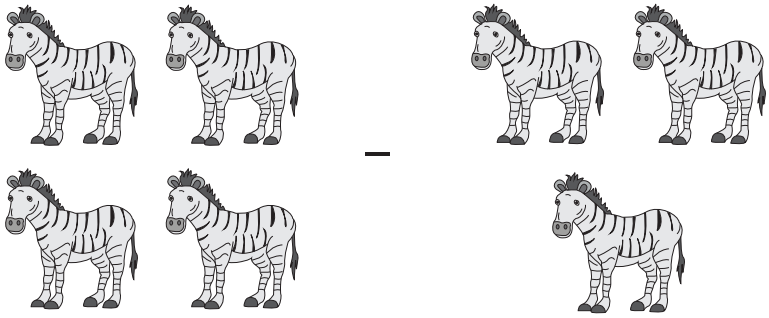

– =

5)

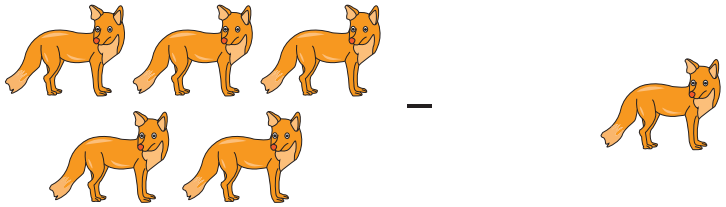

– =

Name _____

Picture Subtraction

Score _____

Answer key

SS:III:01

Count and subtract.

1) 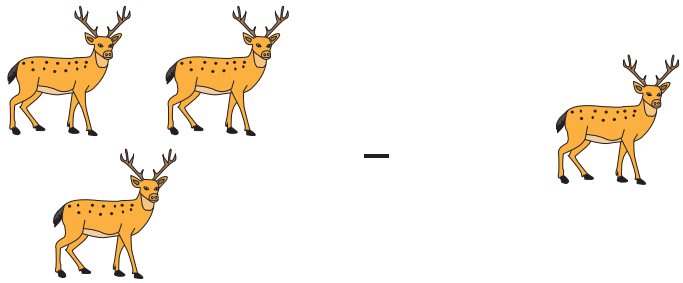

= **2**

2) 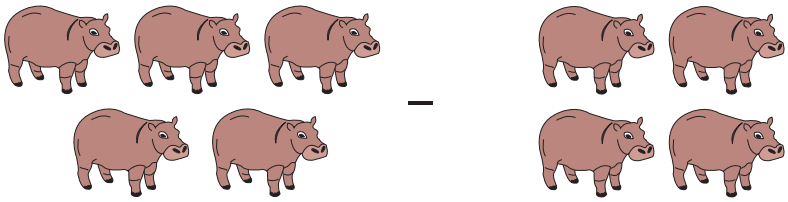

= **1**

3) 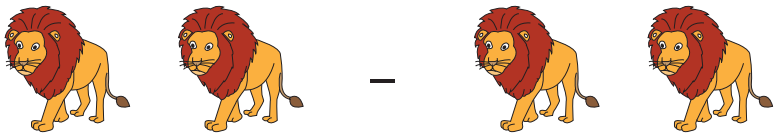

= **0**

4) 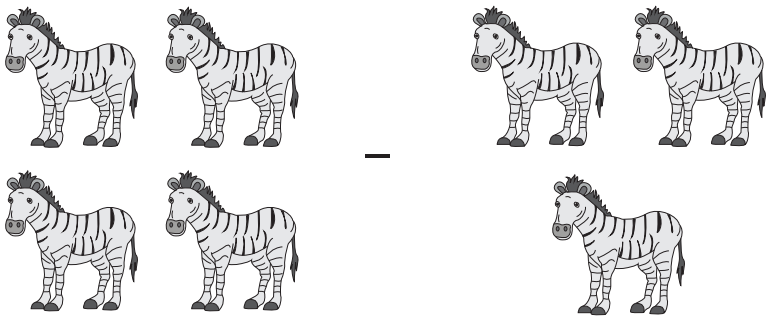

= **1**

5) 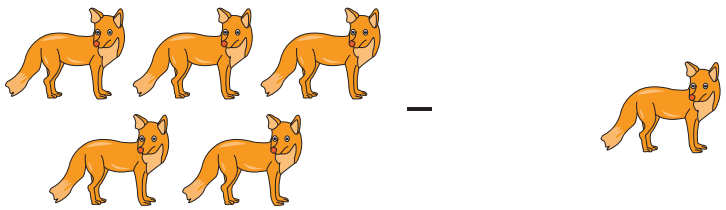

= **4**