Multiplication Sentence

Name _____

Score _____

MS:III:07

Find the number of groups and the number of objects in each group to form a multiplication sentence.

1)

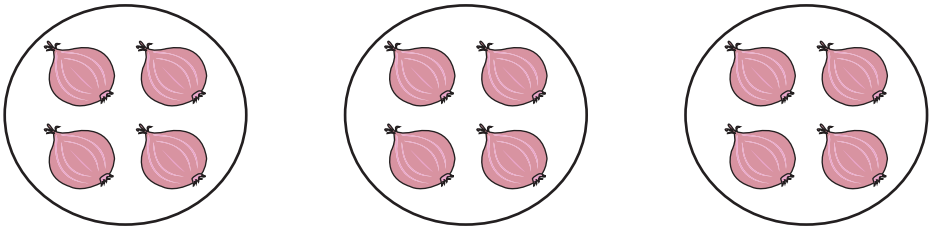

4 × 3 = 12

2)

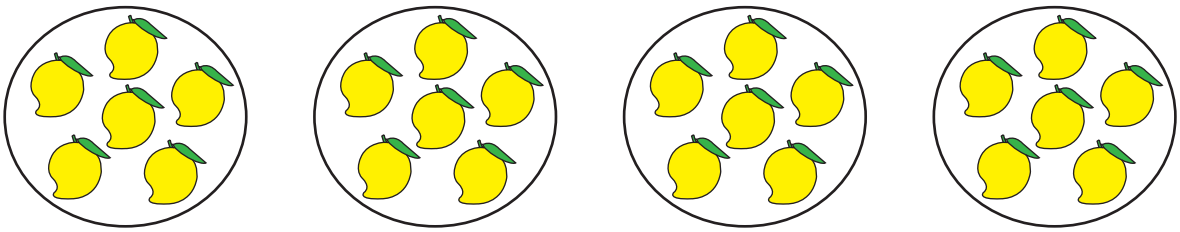

_____

3)

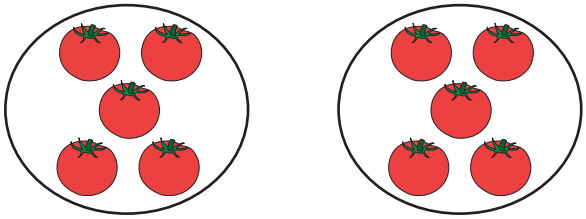

_____

4)

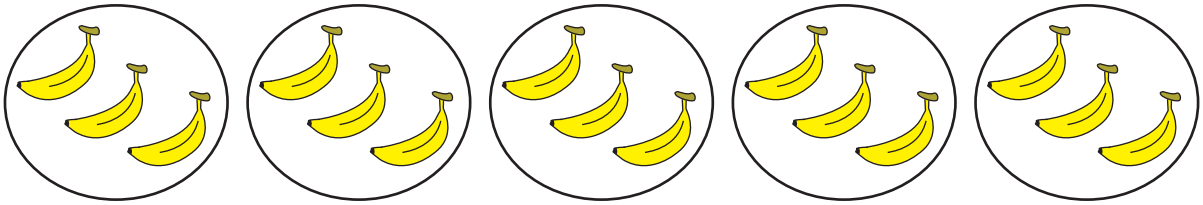

_____

5)

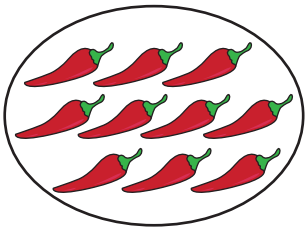

_____

Multiplication Sentence

Name _____

Score _____

Answer key

MS:III:07

Find the number of groups and the number of objects in each group to form a multiplication sentence.

1)

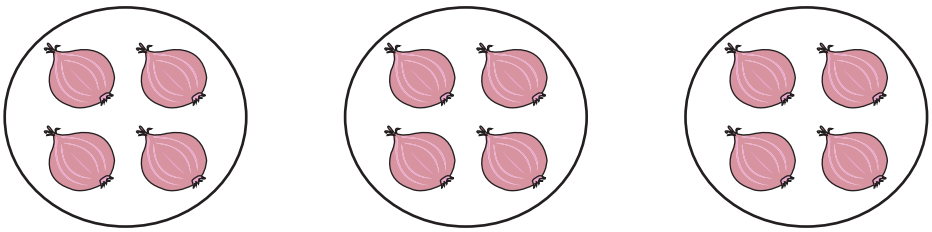

4 × 3 = 12

2)

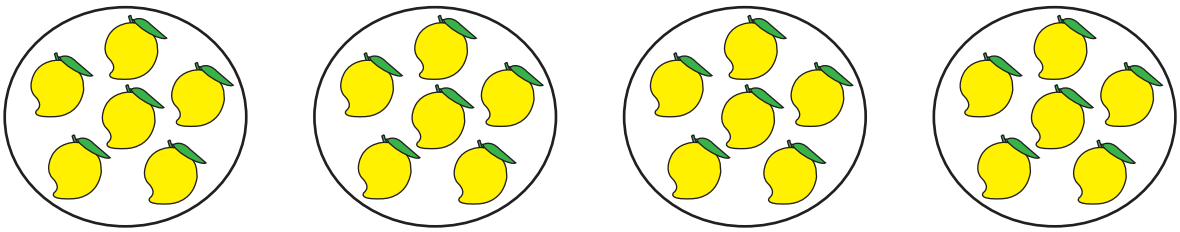

6 × 4 = 24

3)

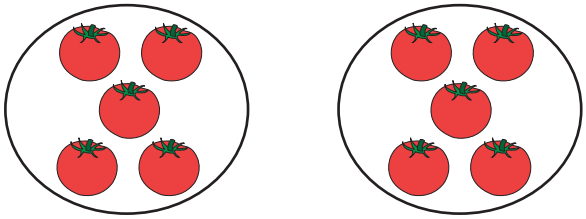

5 × 2 = 10

4)

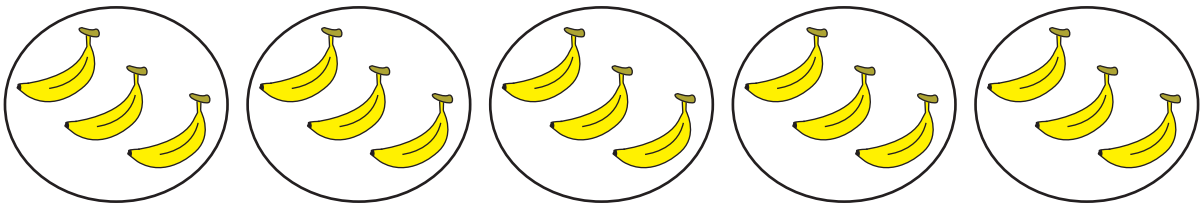

3 × 5 = 15

5)

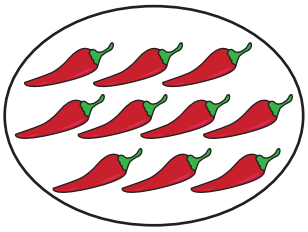

10 × 1 = 10