



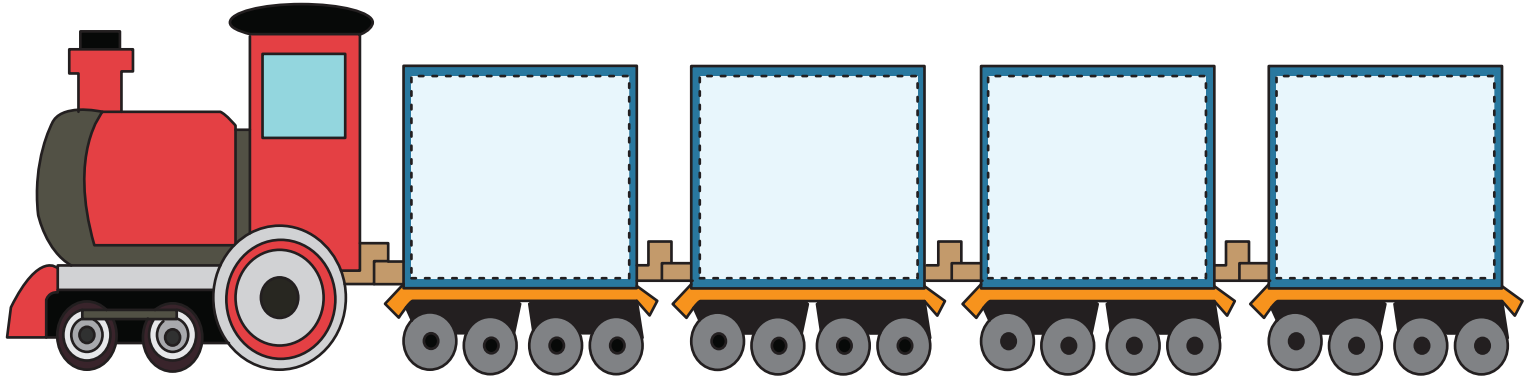
# ORDERING FRACTIONS

Name \_\_\_\_\_

Score \_\_\_\_\_

CO:37

Cut the fractions given below each train and paste it on each compartment in increasing order.



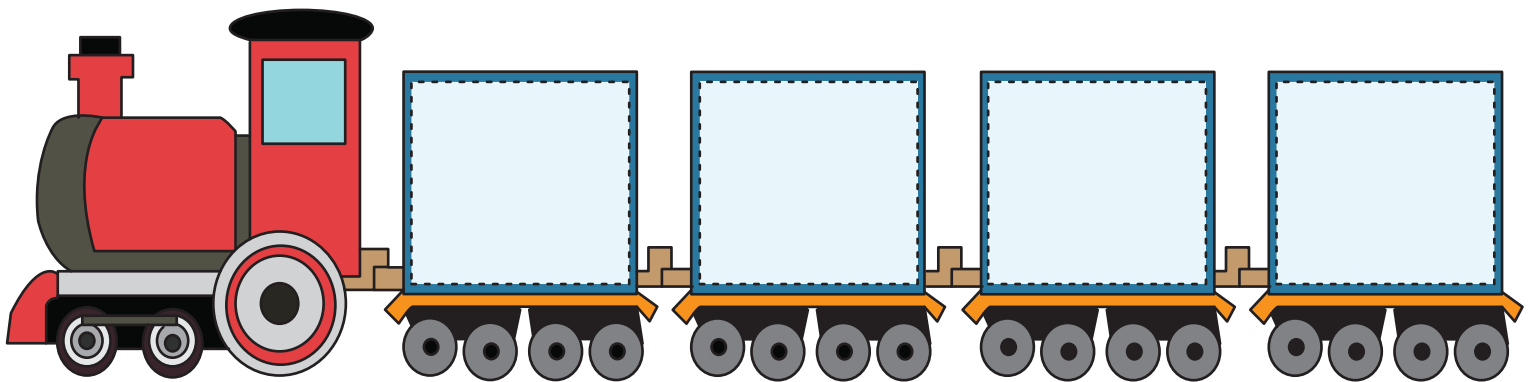
$$\frac{15}{22}$$

$$\frac{21}{22}$$

$$\frac{13}{22}$$

$$\frac{18}{22}$$

Cut the fractions given below each train and paste it on each compartment in decreasing order.



$$\frac{46}{45}$$

$$\frac{4}{5}$$

$$\frac{17}{15}$$

$$\frac{8}{9}$$



# ORDERING FRACTIONS


Name \_\_\_\_\_

Score \_\_\_\_\_

**Answer key**

CO:37

Cut the fractions given below each train and paste it on each compartment in increasing order.



Cut the fractions given below each train and paste it on each compartment in decreasing order.

