MEASURING WEIGHT

Name _____

Score _____

MW:18

Measure the weight of the objects.

1)

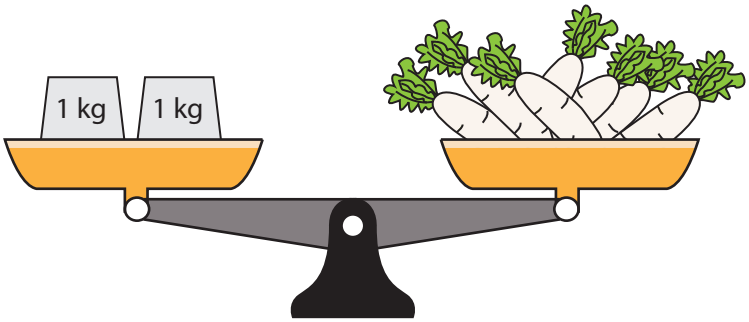

_____ kg

2)

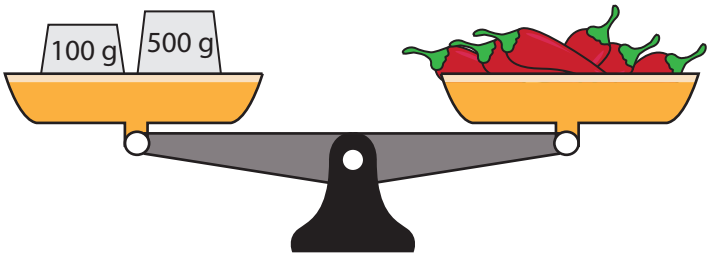

_____ g

3)

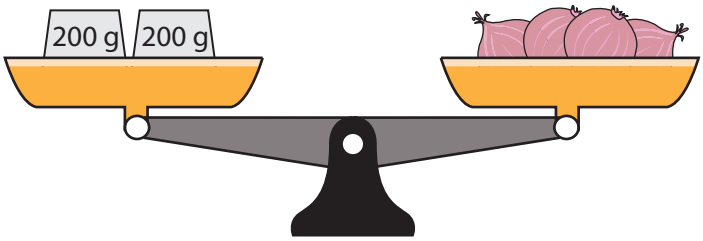

_____ g

4)

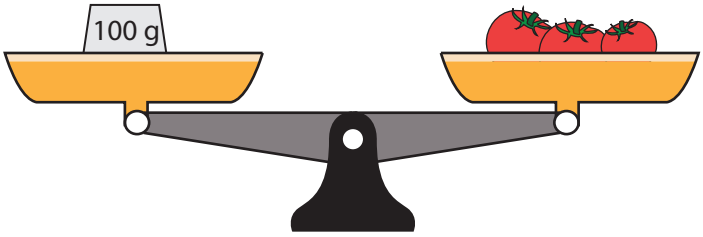

_____ g

5)

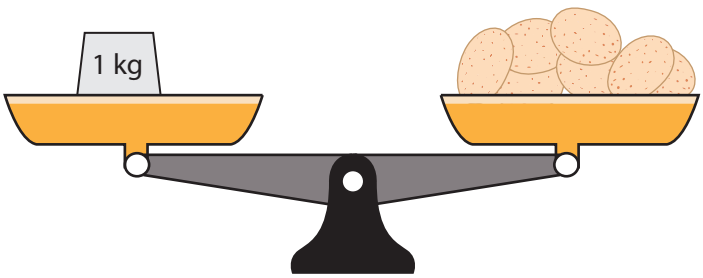

_____ kg

MEASURING WEIGHT

Name _____

Score _____

Answer key

MW:18

Measure the weight of the objects.

1)

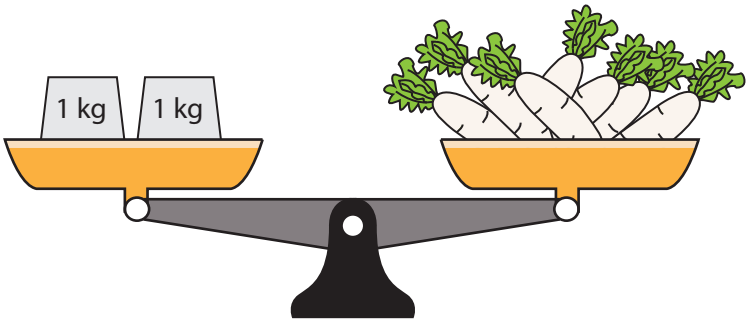

2 kg

2)

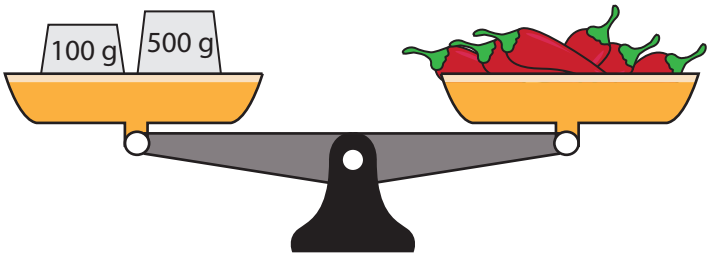

600 g

3)

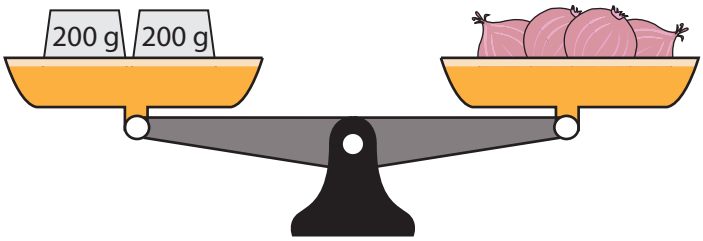

400 g

4)

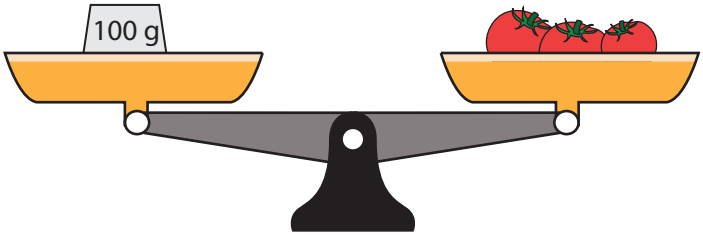

100 g

5)

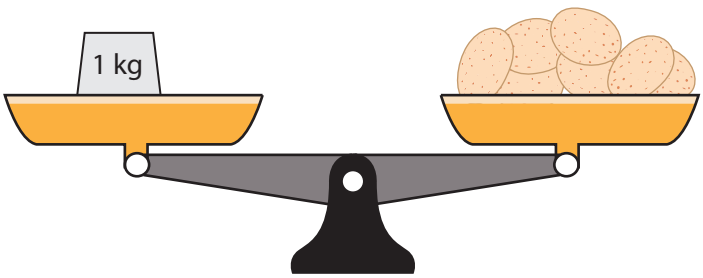

1 kg