DICE - TALLY

Name _____

Score _____

TS33

Count the number of dots in each dice, represent them using tally marks and write then down in numbers.

Dice	Tally Marks	Total
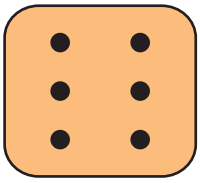		
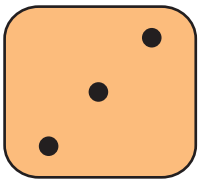		
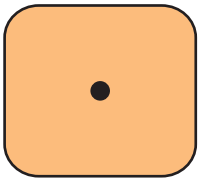		
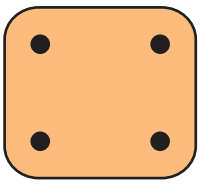		
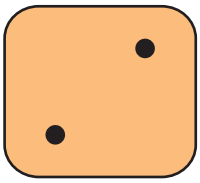		
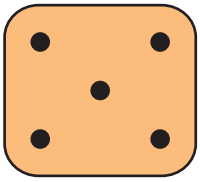		

Name _____

DICE - TALLY

Score _____

Answer key

TS33

Count the number of dots in each dice, represent them using tally marks and write then down in numbers.

Dice	Tally Marks	Total
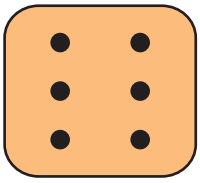	𝍸 I	6
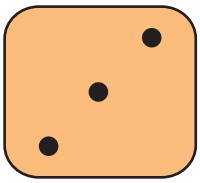	III	3
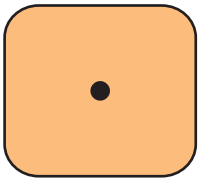	I	1
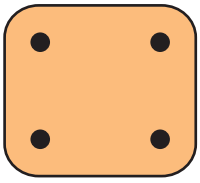	IIII	4
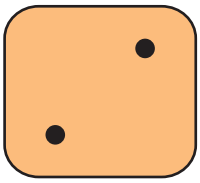	II	2
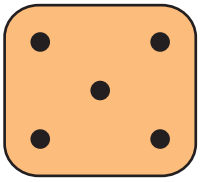	𝍸	5