Picture Subtraction

Name _____

Score _____

SS:III:05

Count the pictures to find the difference.

1)

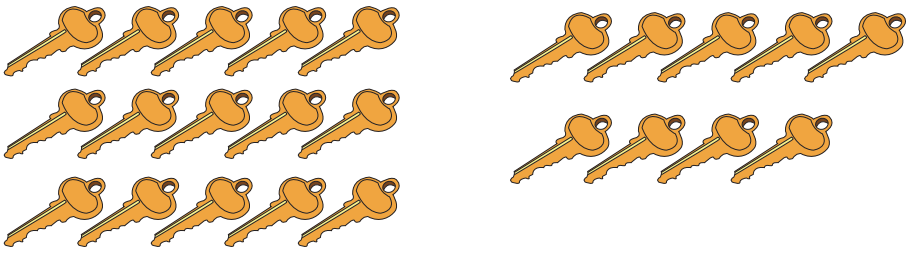

[ ] – [ ] = [ ]

2)

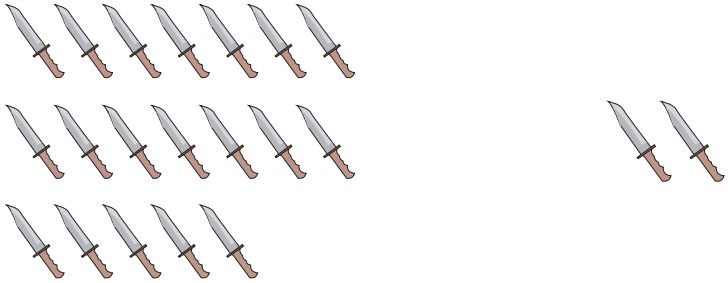

[ ] – [ ] = [ ]

3)

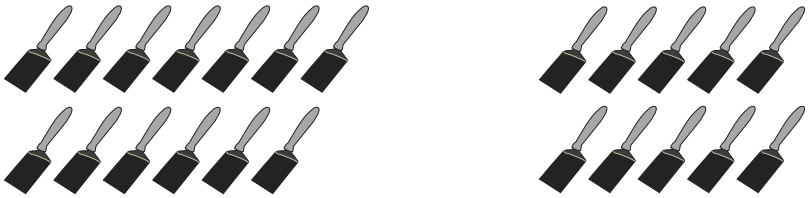

[ ] – [ ] = [ ]

4)

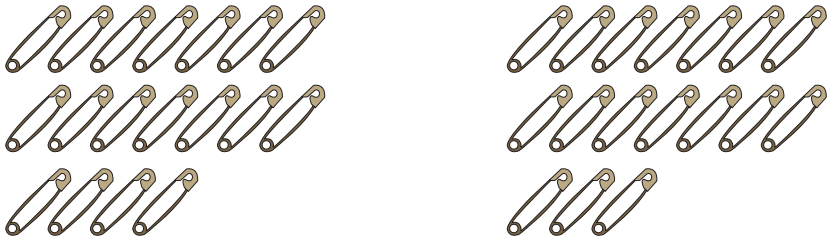

[ ] – [ ] = [ ]

Name _____

Picture Subtraction

Score _____

Answer key

SS:III:05

Count the pictures to find the difference.

1)

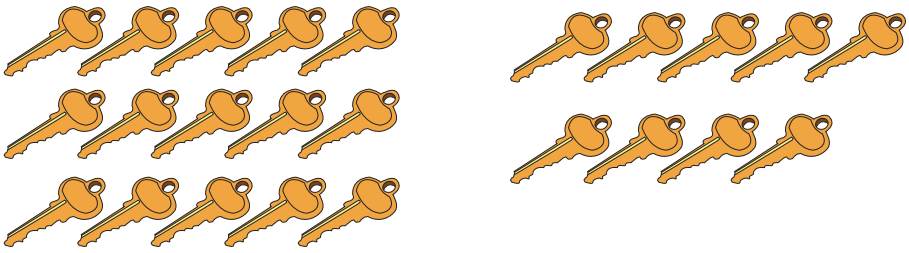

15 – 9 = 6

2)

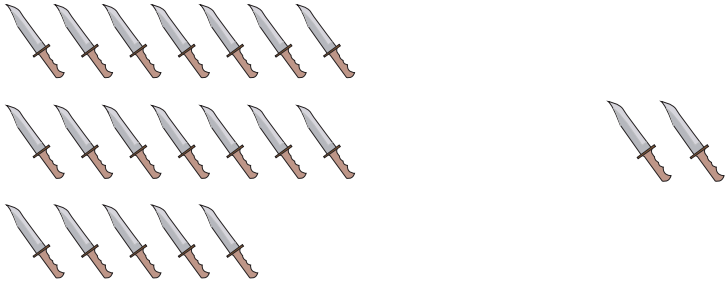

19 – 2 = 17

3)

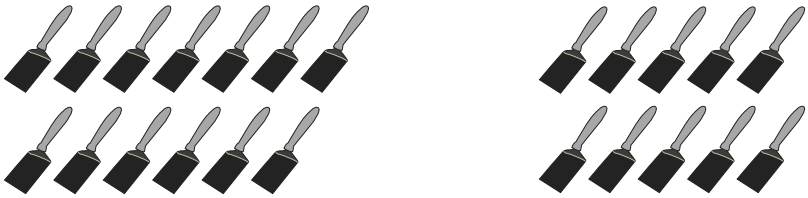

13 – 10 = 3

4)

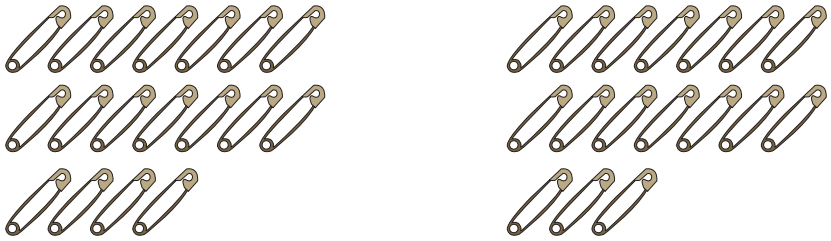

18 – 17 = 1