Tall vs Short

Name _____

Score _____

BMS:I:10

Number the objects from tallest to shortest.

1)

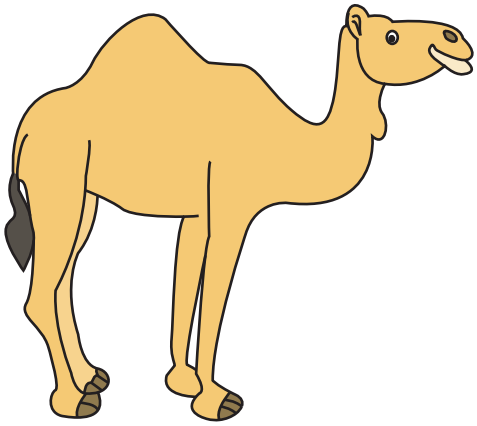

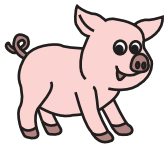

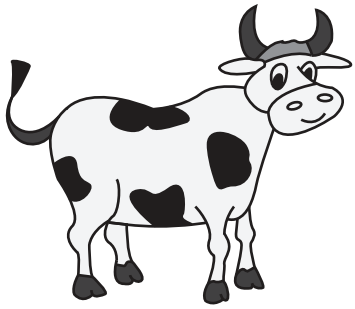

2)

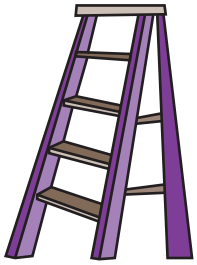

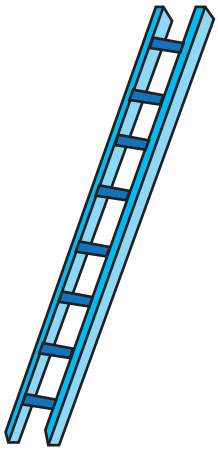

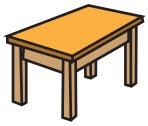

3)

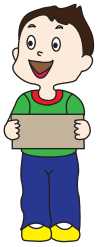

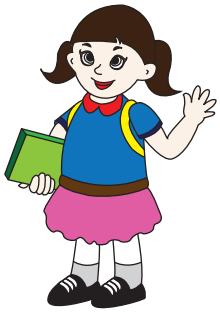

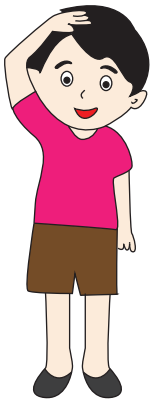

Tall vs Short

Answer key

Name _____

Score _____

BMS:I:10

Number the objects from tallest to shortest.

1)

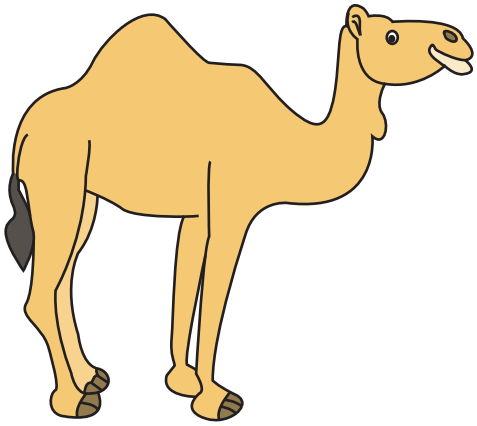

1

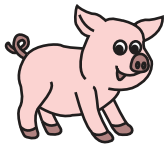

3

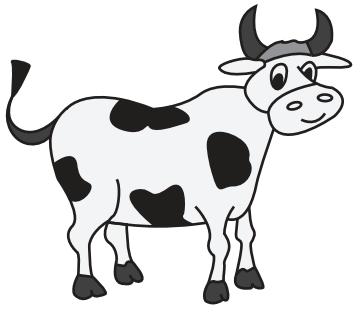

2

2)

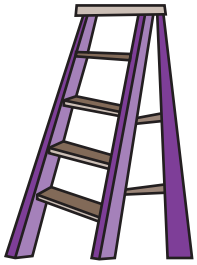

2

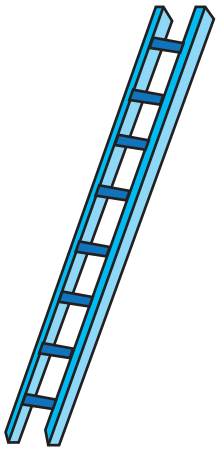

1

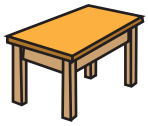

3

3)

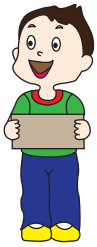

3

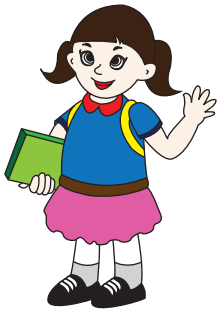

2

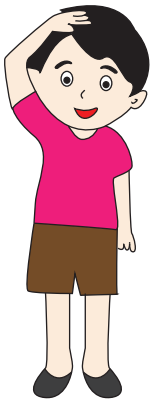

1