Dice Addition

Name _____

Score _____

AS:III:10

Count the dots on each die, write them down and sum up.

1) 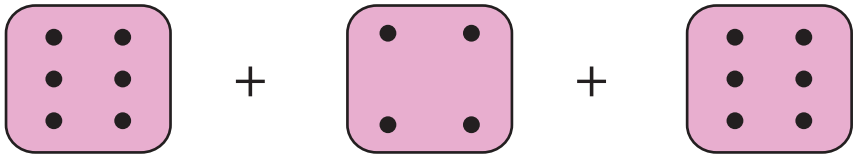

6 + 4 + 6 = 16

2) 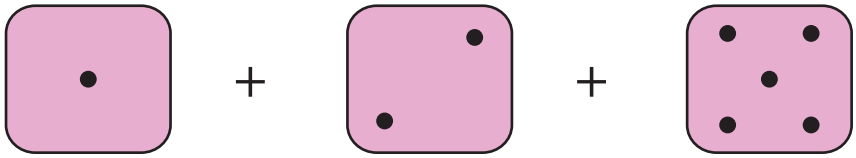

_ + _ + _ = _

3) 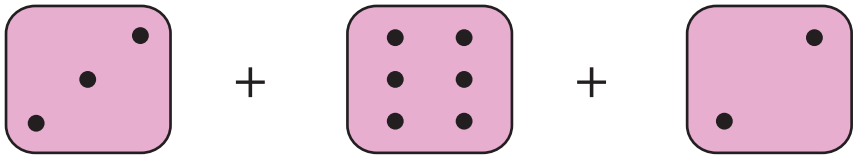

_ + _ + _ = _

4) 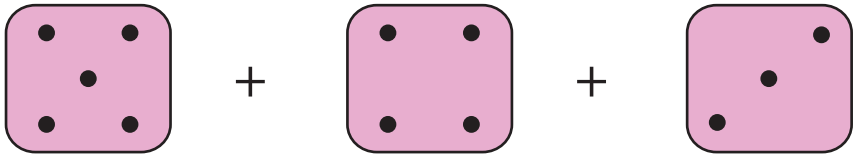

_ + _ + _ = _

5) 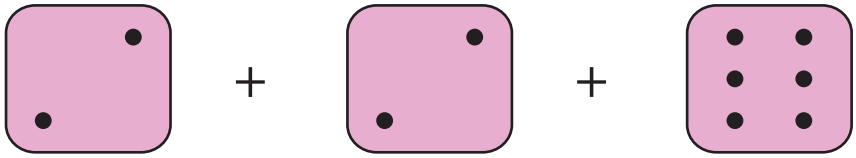

_ + _ + _ = _

Dice Addition

Name _____

Score _____

Answer key

AS:III:10

Count the dots on each die, write them down and sum up.

1) 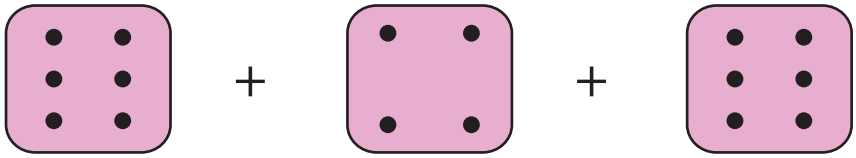

6 + 4 + 6 = 16

2) 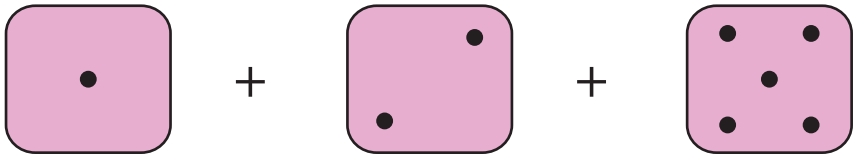

1 + 2 + 5 = 8

3) 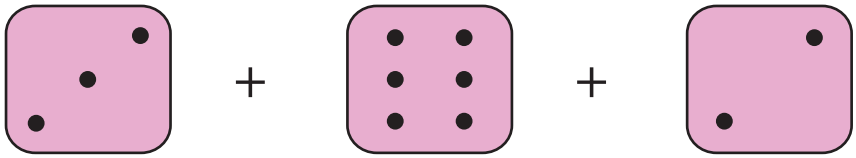

3 + 6 + 2 = 11

4) 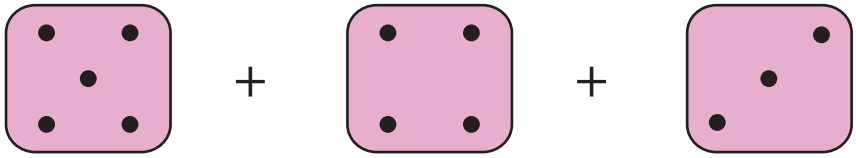

5 + 4 + 3 = 12

5) 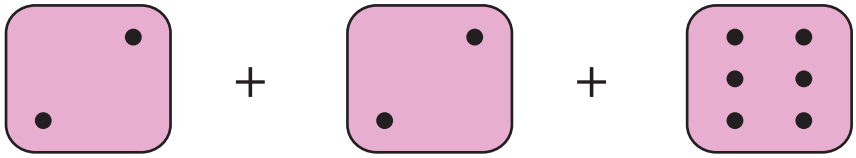

2 + 2 + 6 = 10