Dice Addition

Name _____

Score _____

AS:III:08

Count the dots on each die and add them.

1) 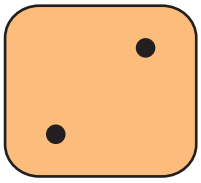 + 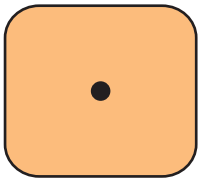 = 3

2) 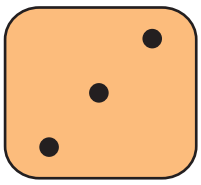 + 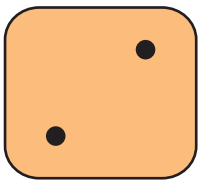 = ☐

3) 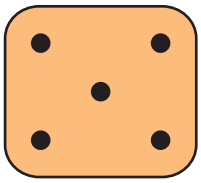 + 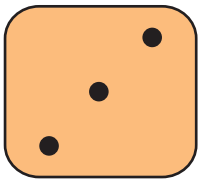 = ☐

4) 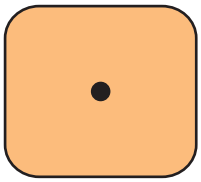 + 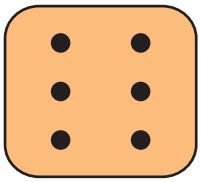 = ☐

5) 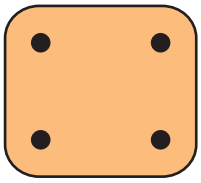 + 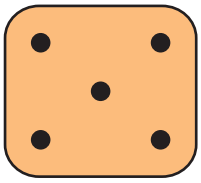 = ☐

6) 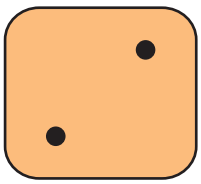 + 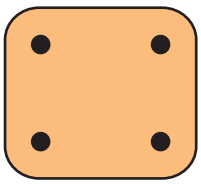 = ☐

Dice Addition

Name _____

Score _____

Answer key

AS:III:08

Count the dots on each die and add them.

1) 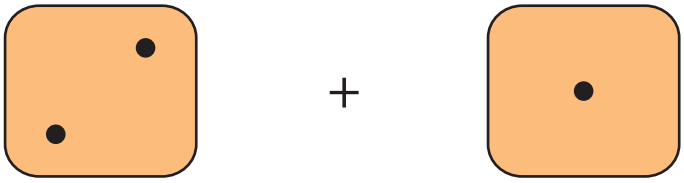 = **3**

2) 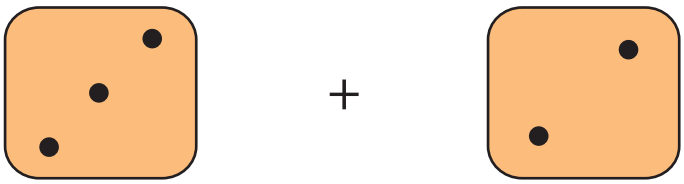 = **5**

3) 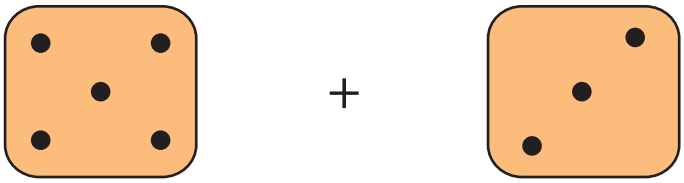 = **8**

4) 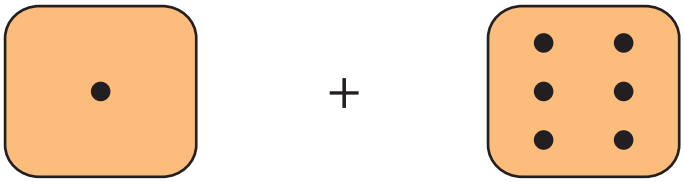 = **7**

5) 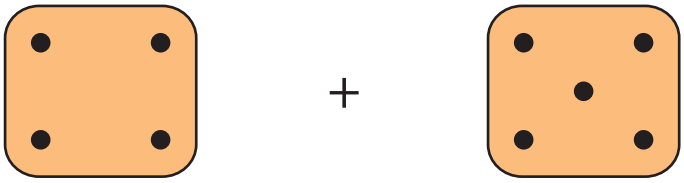 = **9**

6) 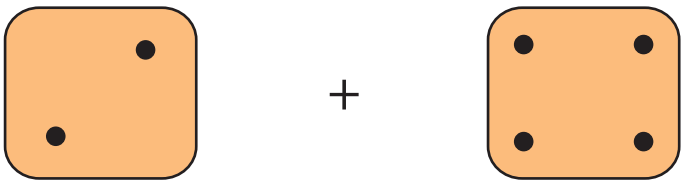 = **6**