Dice Addition

Name _____

Score _____

AS:III:07

Count the dots on each die and add them.

1) 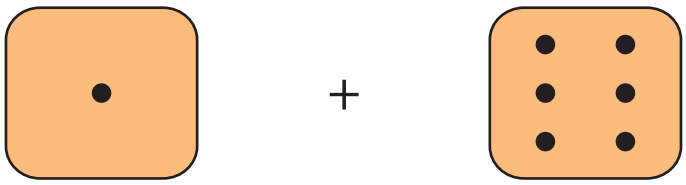 + = **7**

2) 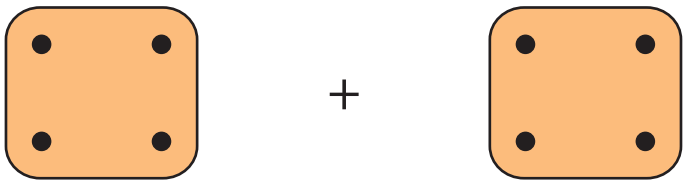 + = _____

3) 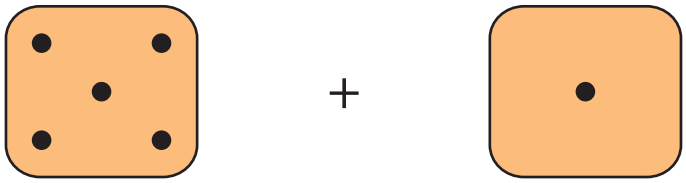 + = _____

4) 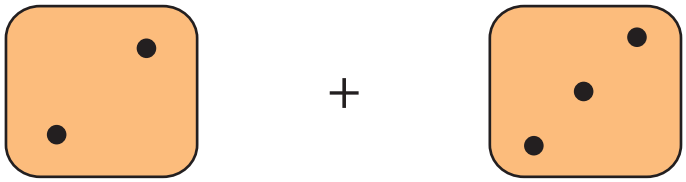 + = _____

5) 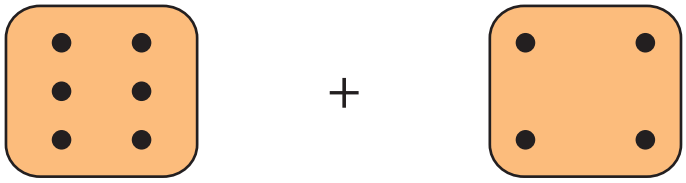 + = _____

6) 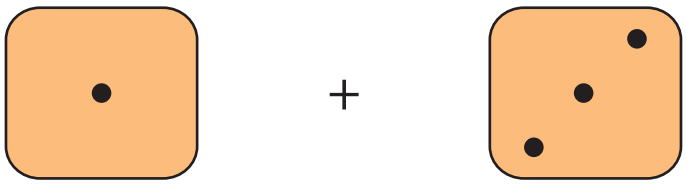 + = _____

Dice Addition

Name _____

Score _____

Answer key

AS:III:07

Count the dots on each die and add them.

1) 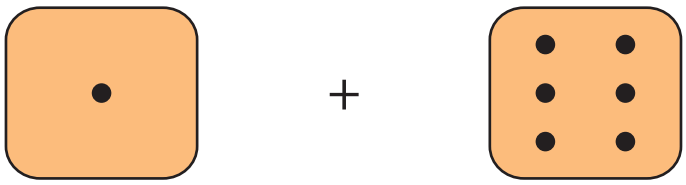 = **7**

2) 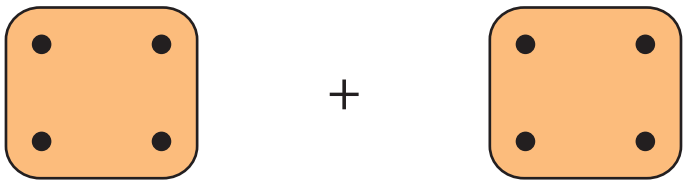 = **8**

3) 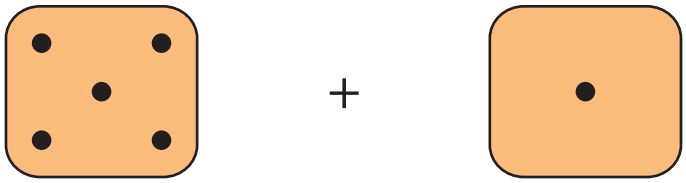 = **6**

4) 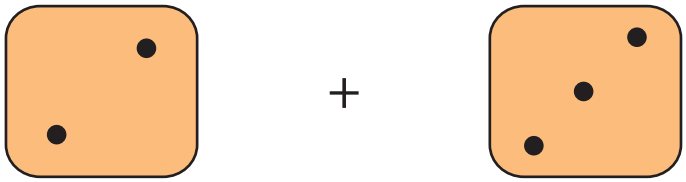 = **5**

5) 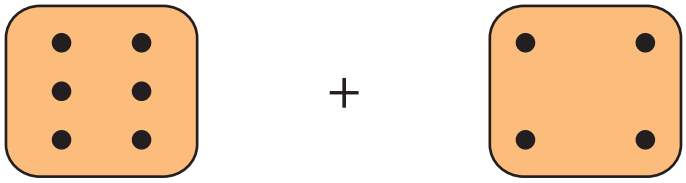 = **10**

6) 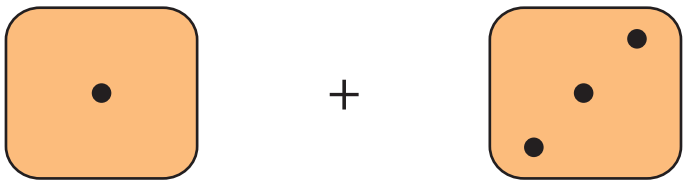 = **4**